How to Read the Clock to find the Time in Hour Half Hour or Quarter Hour

13 minutes

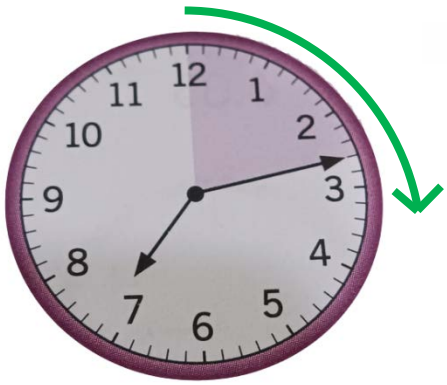

Roma arrives at a party at 7:13 p.m.

7:13 is 13 minutes after 7 o' clock.

You can also say that 7:13 is 13 minutes past 7.

10 minutes

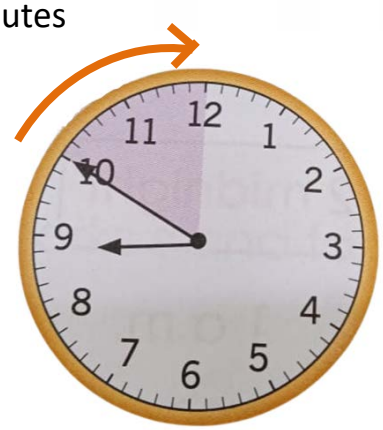

She leaves the party at 8:50 p.m.

8:50 is 10 minutes before 9 o'clock.

You can also say that 8:50 is 10 minutes to 9.

How to Read the Clock to find the Time in Hour Half Hour or Quarter Hour

Bubbles ate his breakfast at 20 minutes past 8. Jimbo ate his breakfast at 10 minutes to 8. Who ate his breakfast earlier?

20 minutes

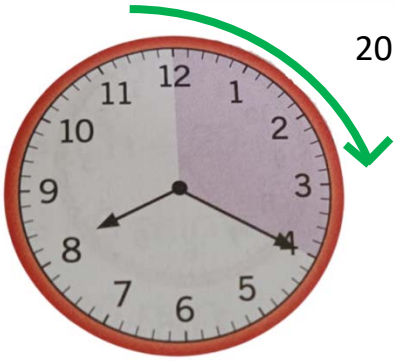

20 minutes past 8 or 8:20 a.m.

10 minutes

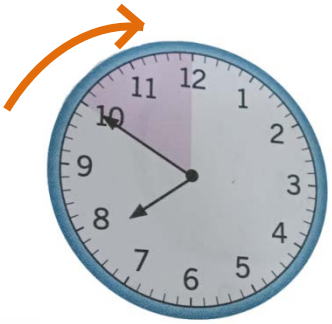

10 minutes to 8 or 7:50 a.m.

Jimbo ate his breakfast earlier.

Twinkle started reading a book at 10:15 a.m

15 minutes

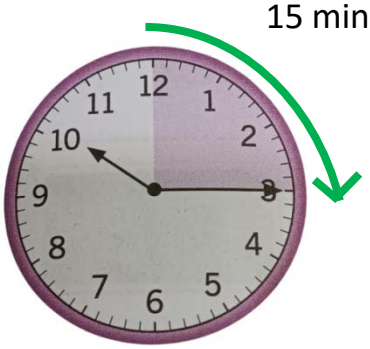

You can also say that Twinkle started reading the book at a **quarter past 10**.

Twinkle stopped reading the book at 10:45 a.m.

You can also say that Twinkle stopped reading at a **quarter to** 11.

15 minutes

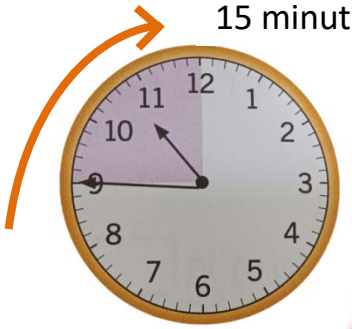