TIME

Notes

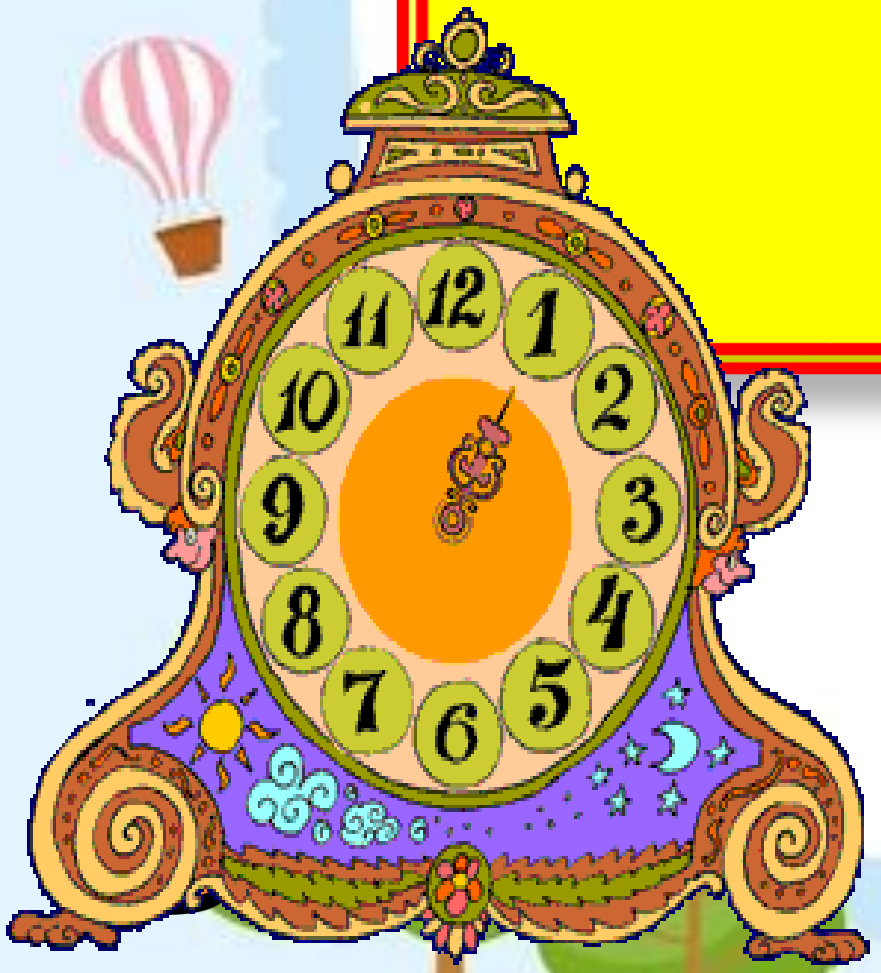

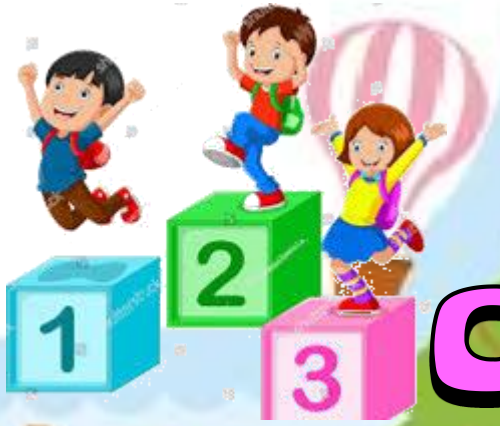

Days of a Week

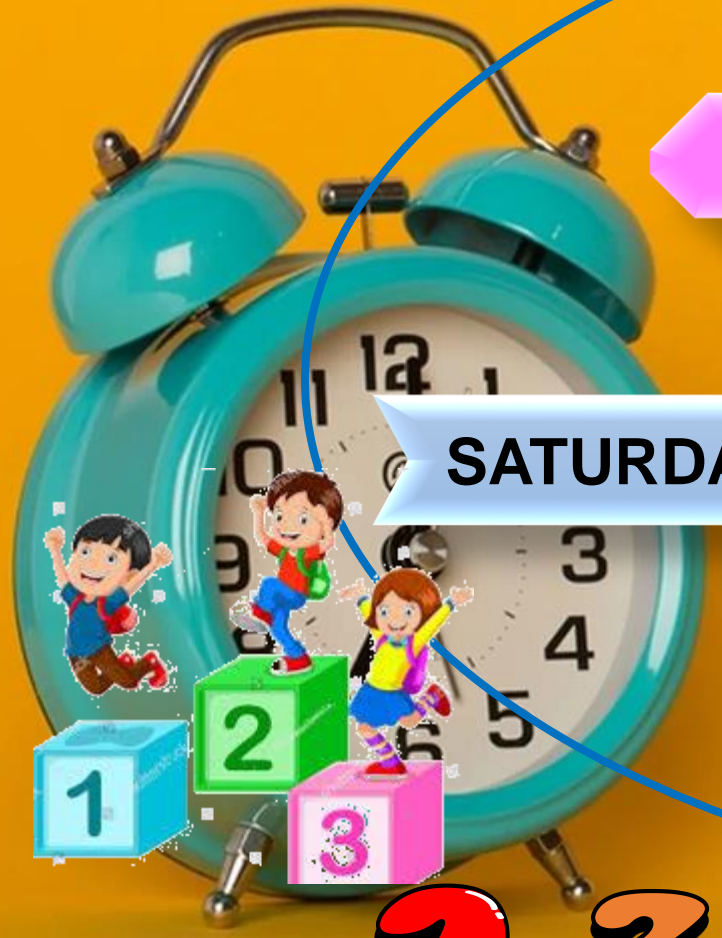

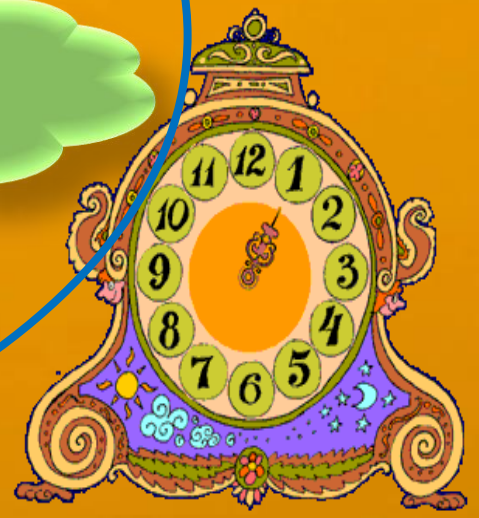

Week

- MONDAY
- TUESDAY
- WEDNESDAY
- THURSDAY
- FRIDAY
- SATURDAY
- SUNDAY

1 2 3 4 5 6 7 8 9 0+

Months of a Year

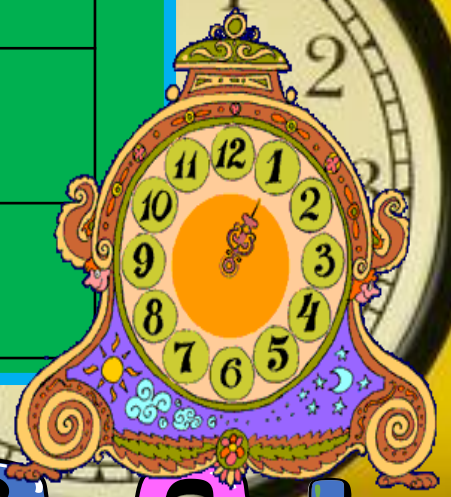

1	JANUARY
2	FEBRUARY
3	march
4	APRIL
5	MAY
6	JUNE
7	JULY
8	AUGUST
9	September
10	OCTOBER
11	NOVEMBER
12	DECEMBER

1 2 3 4 5 6 7 8 9 0 +

Provide the following general knowledge :

1. Our Independence Day falls in August.
2. Our Republic Day falls in January.
3. Mahatma Gandhi’s birthday falls in October.
4. Children’s Day falls in November.

1.

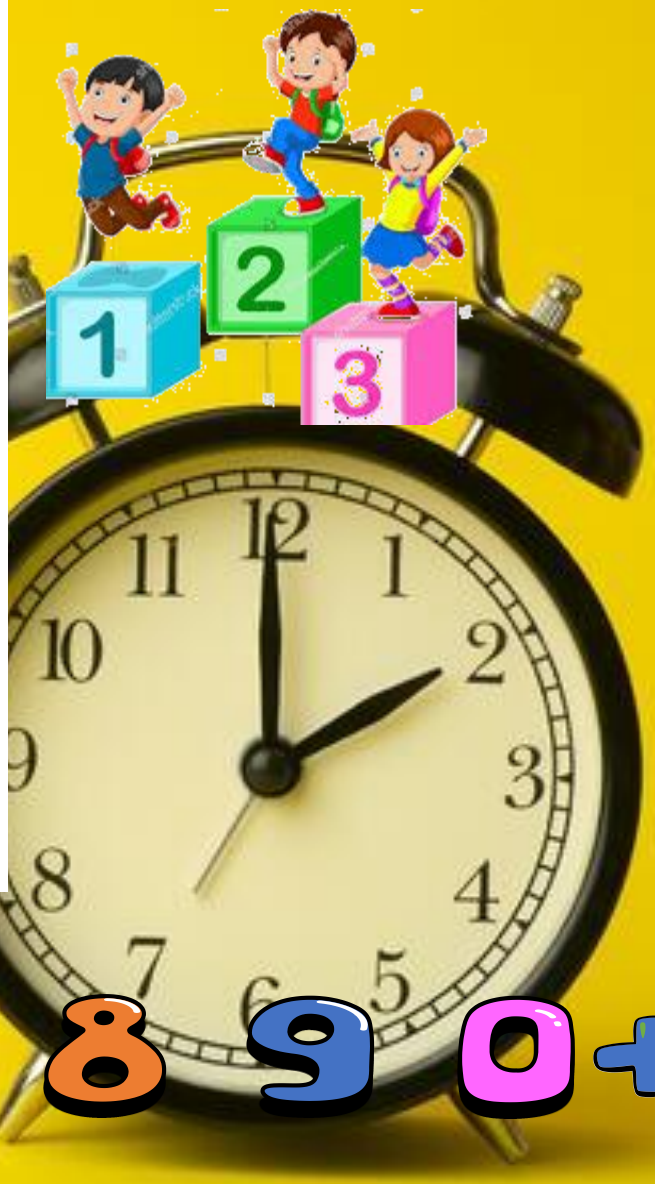

Our Independence Day falls in August.

2022

August

Sun	Mon	Tue	Wed	Thu	Fri	Sat
	1	2	3	4	5	6
7	8	9	10	11	12	13
14	15	16	17	18	19	20
21	22	23	24	25	26	27
28	29	30	31			

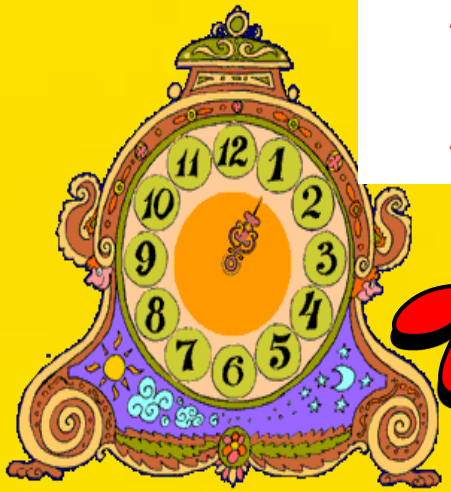

1 2 3 4 5 6 7 8 9 0+

2.

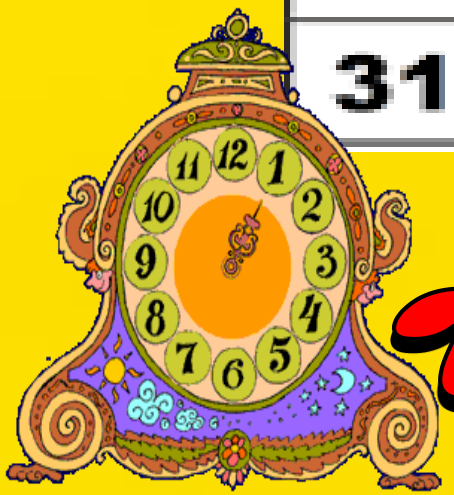

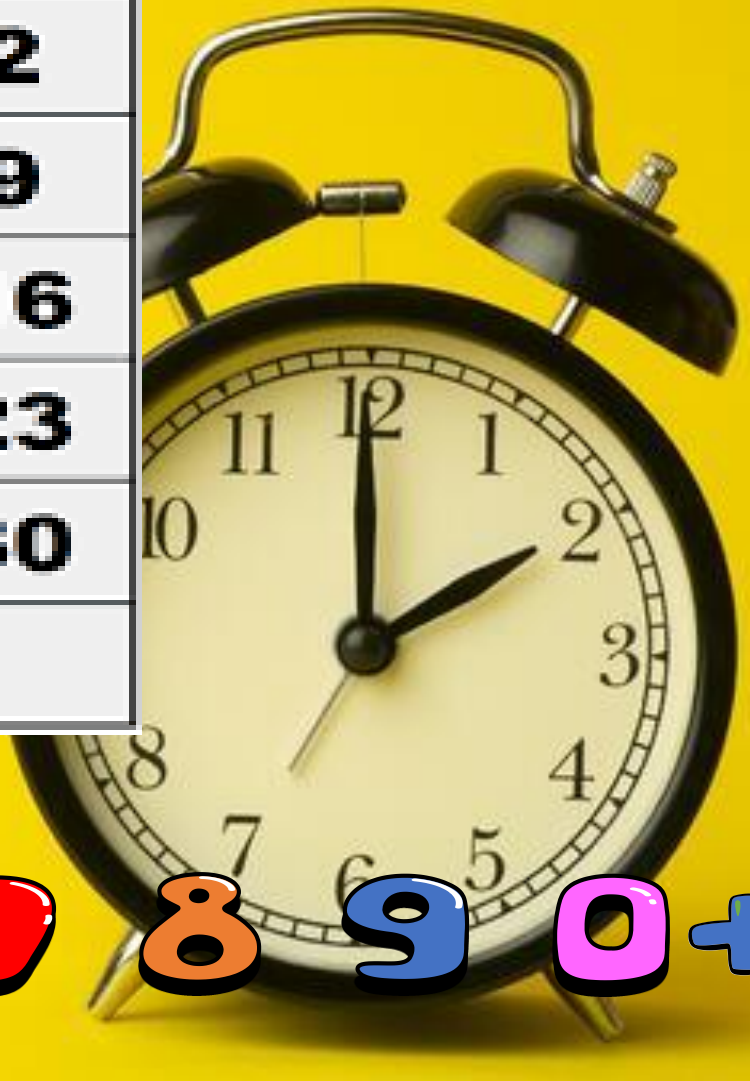

Our Republic Day falls in January.

JANUARY 2022

MON	TUE	WED	THU	FRI	SAT	SUN
					1	2
3	4	5	6	7	8	9
10	11	12	13	14	15	16
17	18	19	20	21	22	23
24	25	26	27	28	29	30
31						

3.

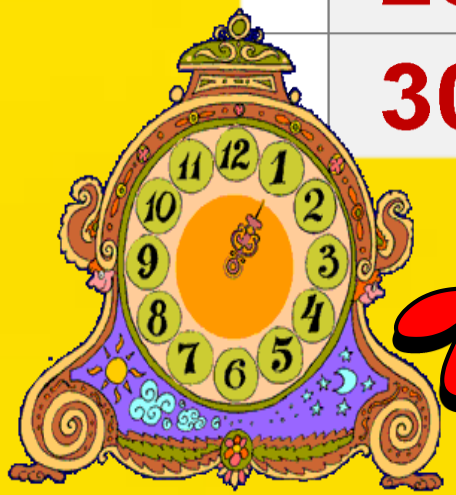

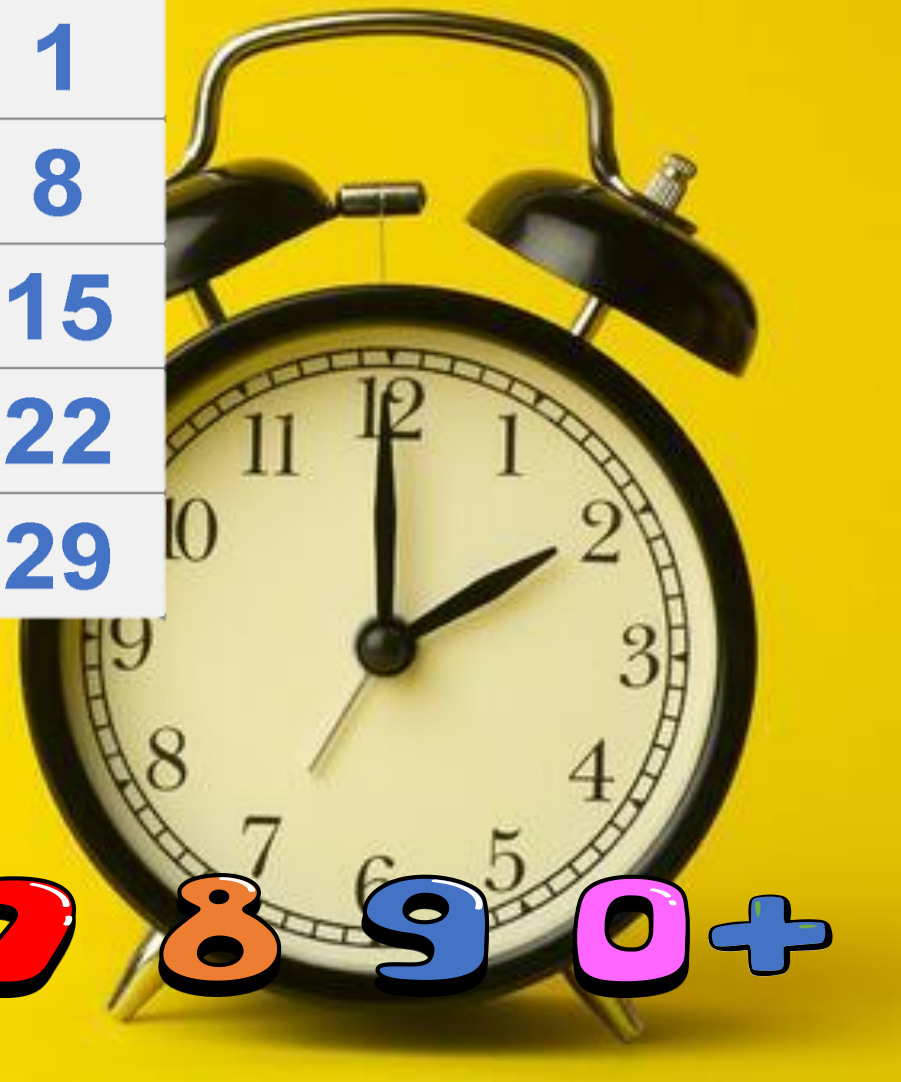

Mahatma Gandhi’s birthday falls in October.

October 2022

No.	Sun	Mon	Tue	Wed	Thu	Fri	Sat
39							1
40	2	3	4	5	6	7	8
41	9	10	11	12	13	14	15
42	16	17	18	19	20	21	22
43	23	24	25	26	27	28	29
	30	31					

4.

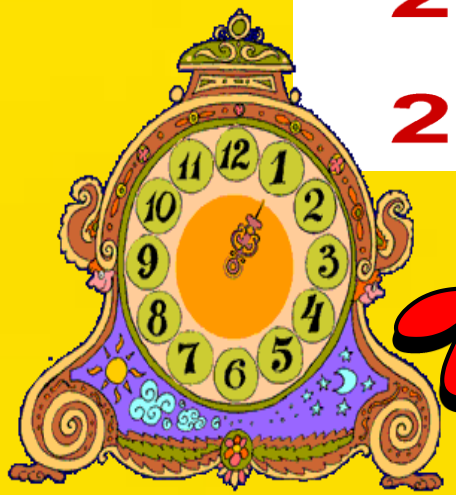

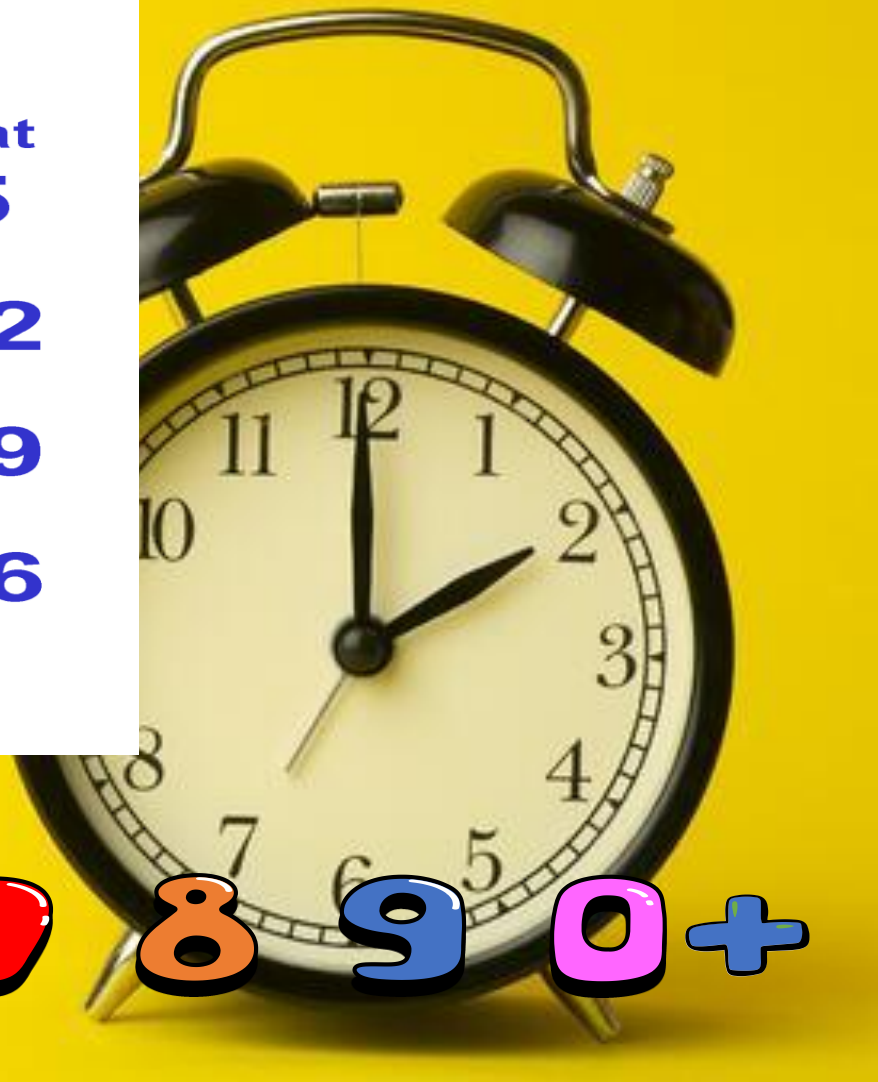

Children’s Day falls in November.

2022

November

Sun	Mon	Tue	Wed	Thu	Fri	Sat
		1	2	3	4	5
6	7	8	9	10	11 Veterans Day	12
13	14	15	16	17	18	19
20	21	22	23	24 Thanksgiving Day	25	26
27	28	29	30			

READING A CLENDAR

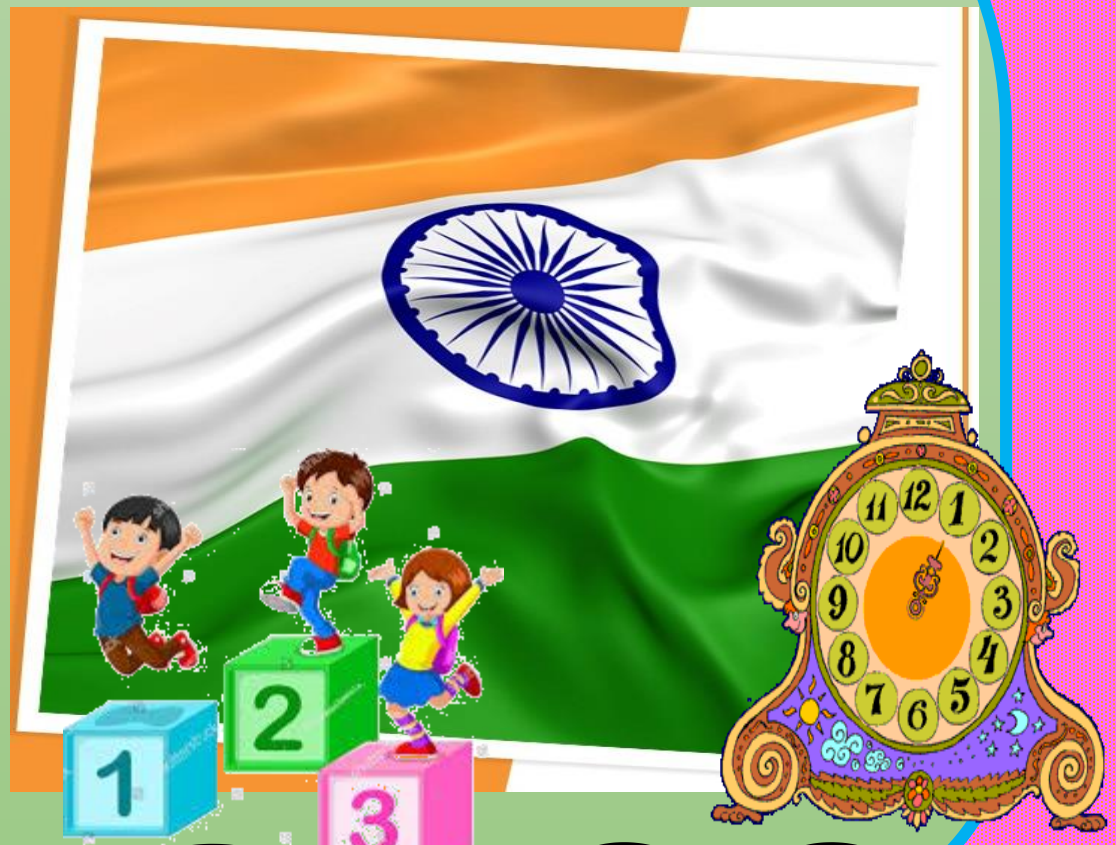

Read the calendar and tick (√) the correct answers

August 2022						
M	T	W	T	F	S	S
1	2	3	4	5	6	7
8	9	10	11	12	13	14
15	16	17	18	19	20	21
22	23	24	25	26	27	28
29	30	31				

Monday 15th Aug 2022

1 2 3 4 5 6 7 8 9 0+

Measuring Time

Sometimes, we measure time by looking the position of the Sun.

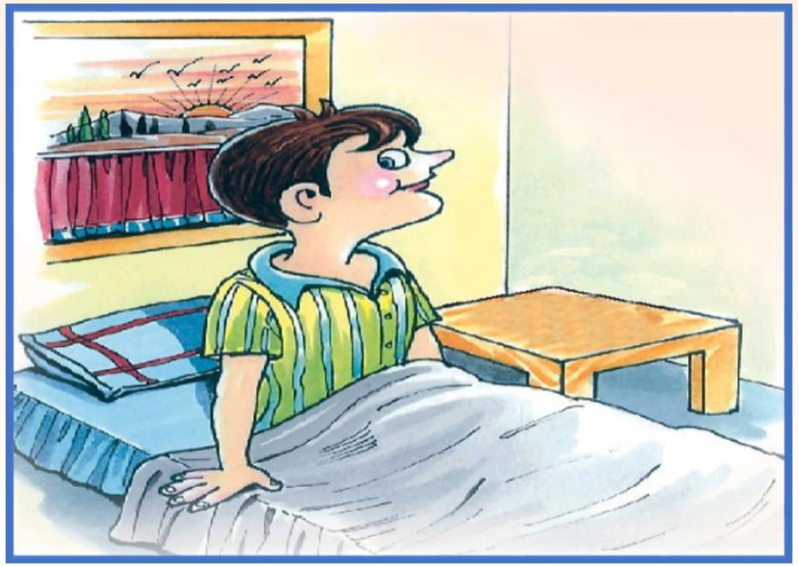

When the Sun rises, we call it **early morning.**

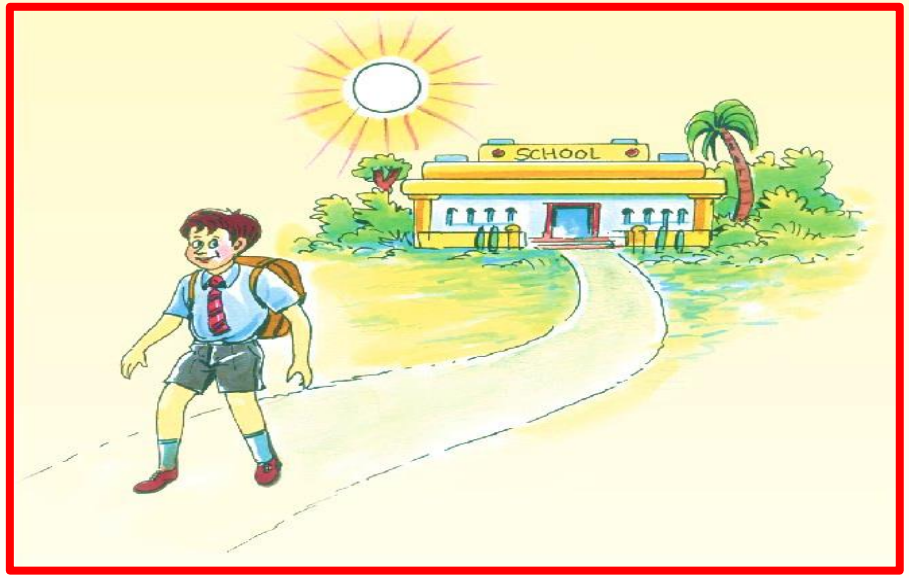

When the Sun is right above our head, we call it **noon.**

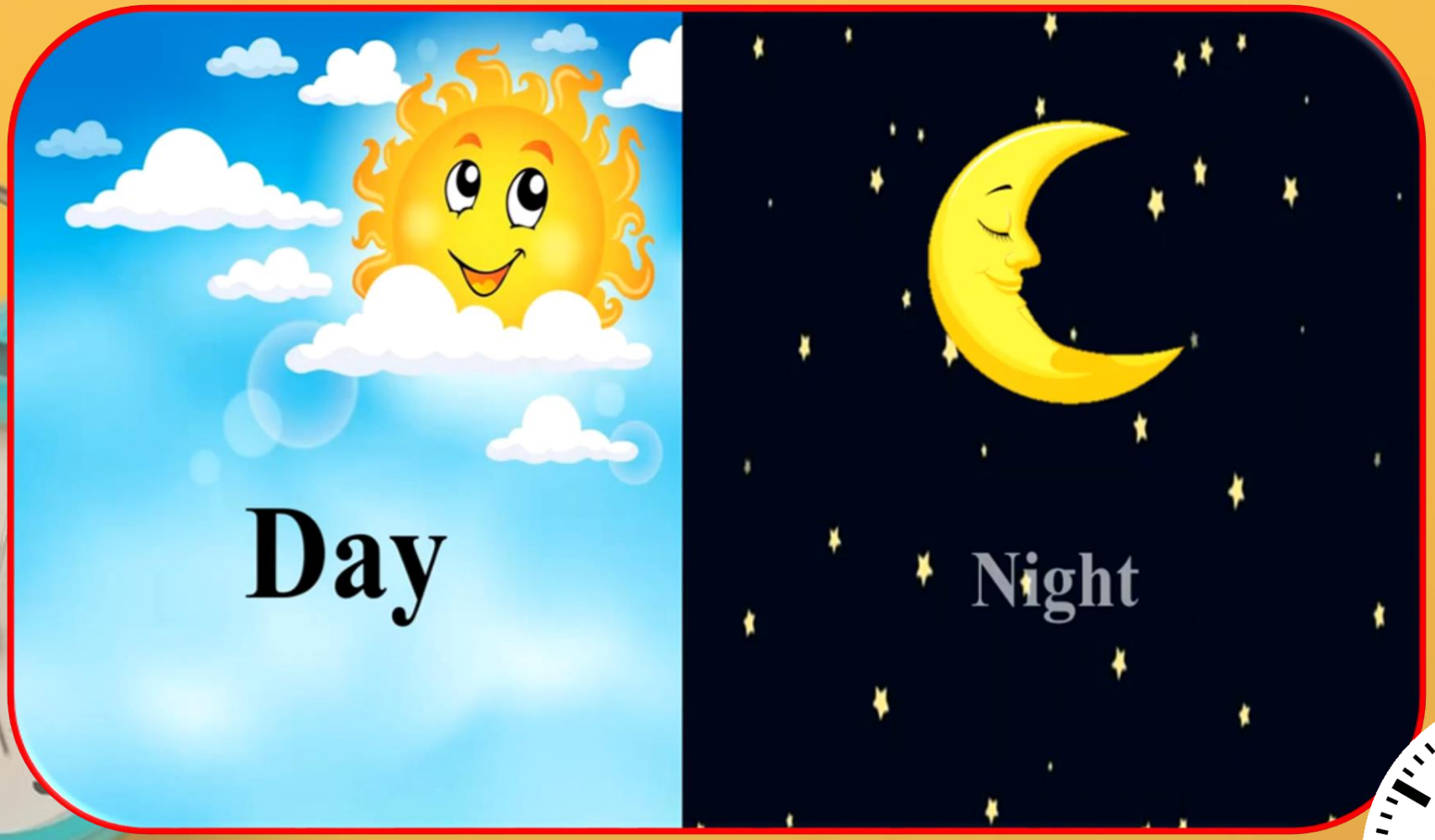

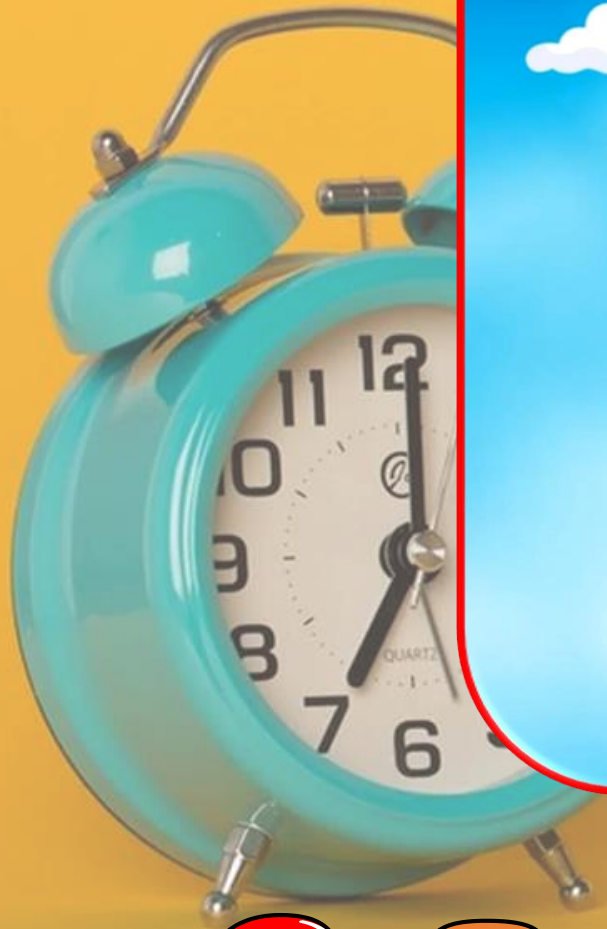

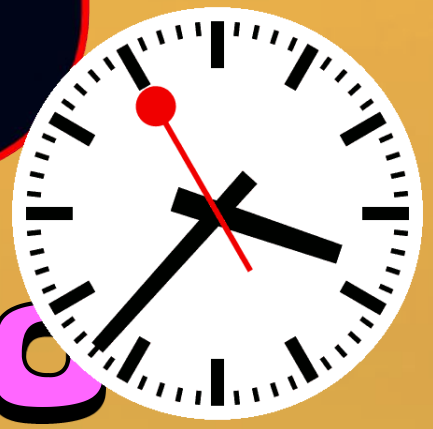

1 2 3 4 5 6 7 8 9 0

Sometimes, we measure time by looking the position of the Sun.

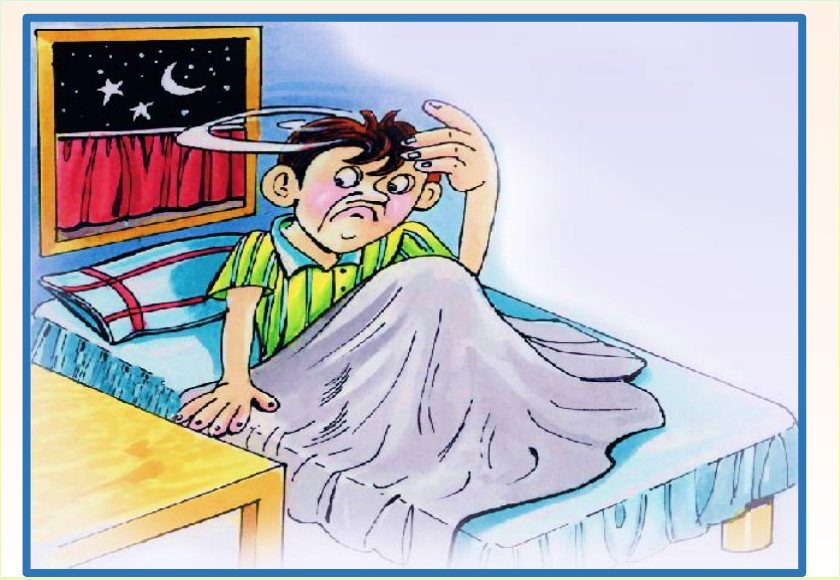

There is no Sunlight, it is dark outside. We see stars in the sky. We call it night.

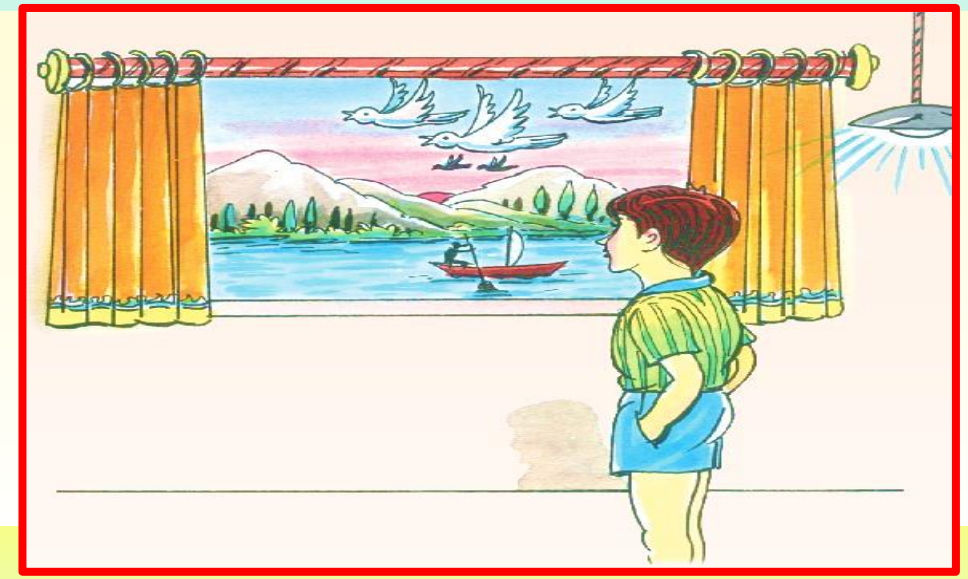

We cannot see the Sun. We can see that the birds returning back to their nests. Sunlight fades away.We call it evening.

Daily Activities

1.

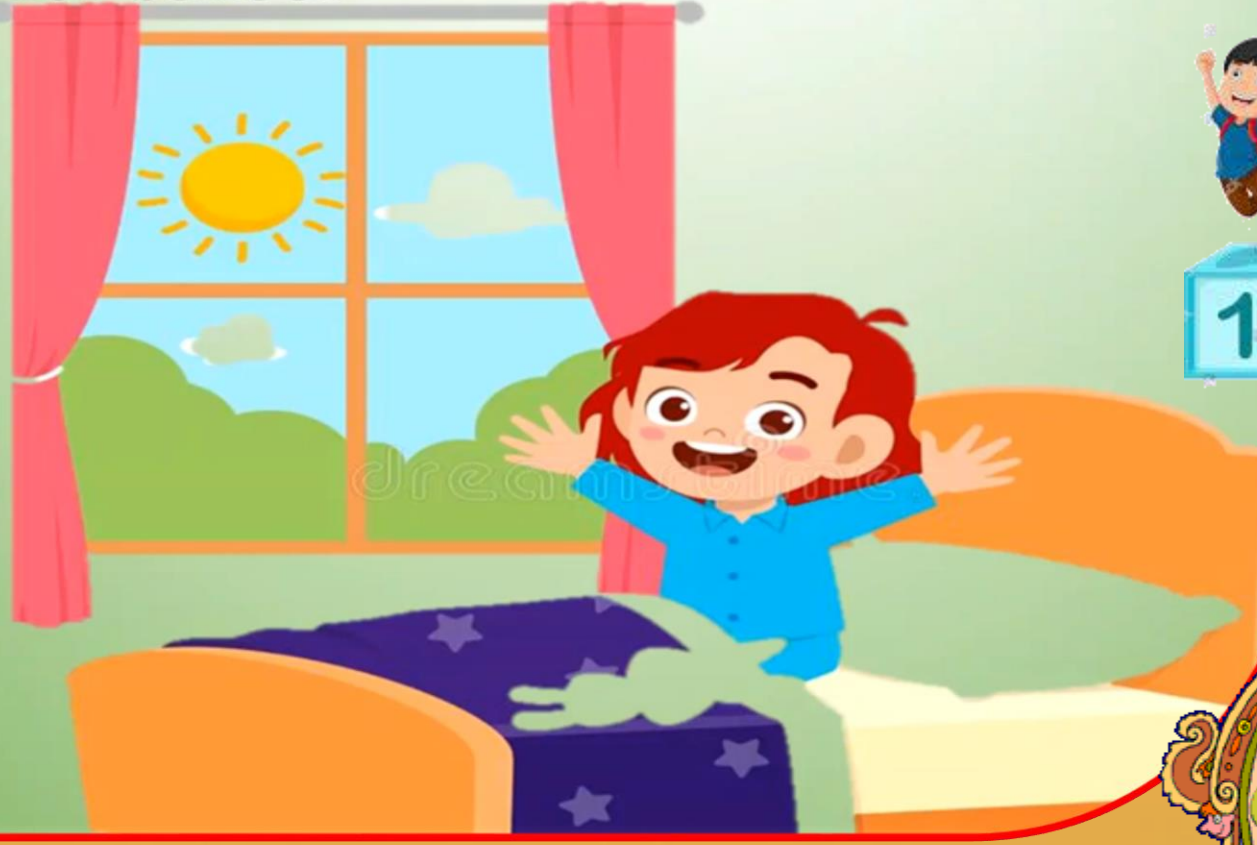

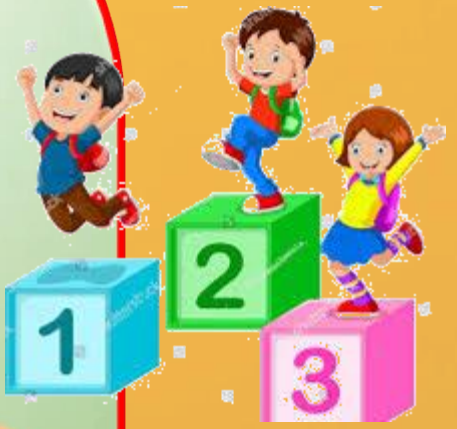

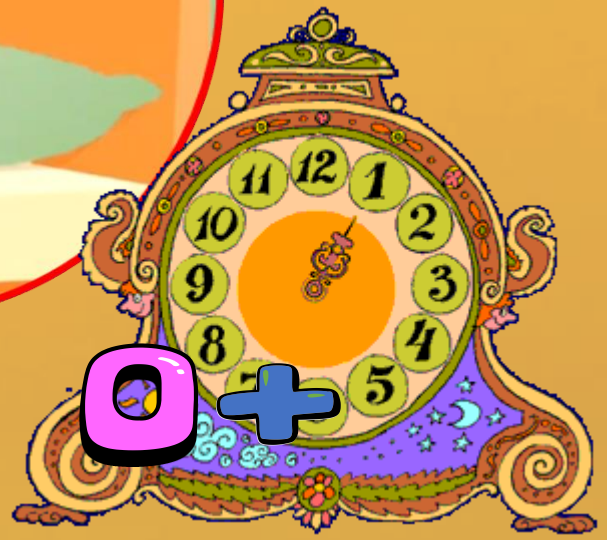

Get up for school

1 2 3 4 5 6 7 8 9 0+

Write the time of the day (Morning, Evening, Noon, Night), when you do the following activities :

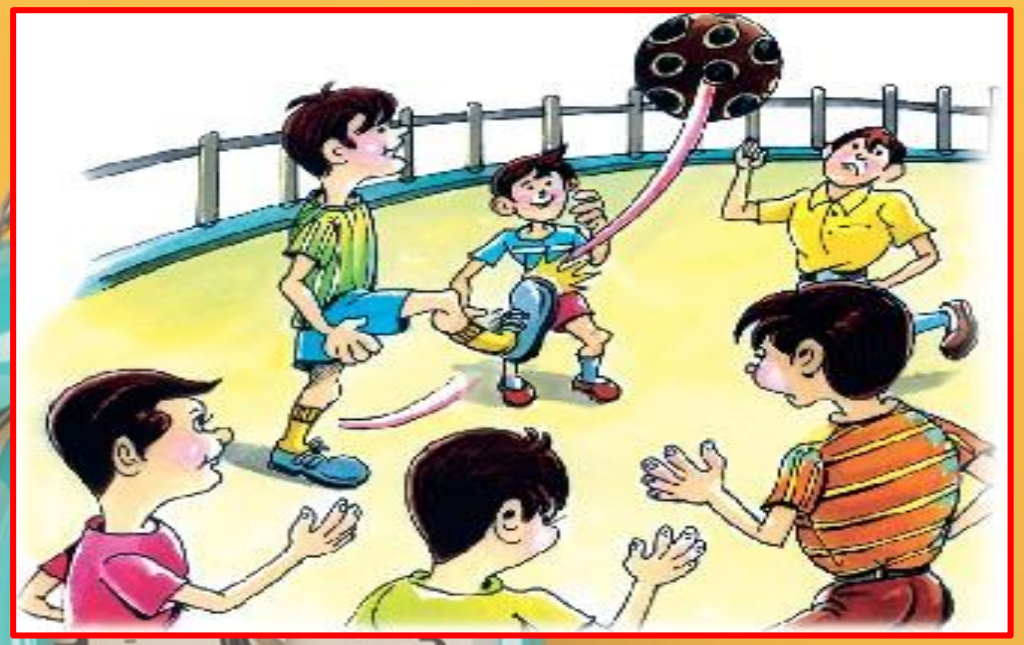

EVENING

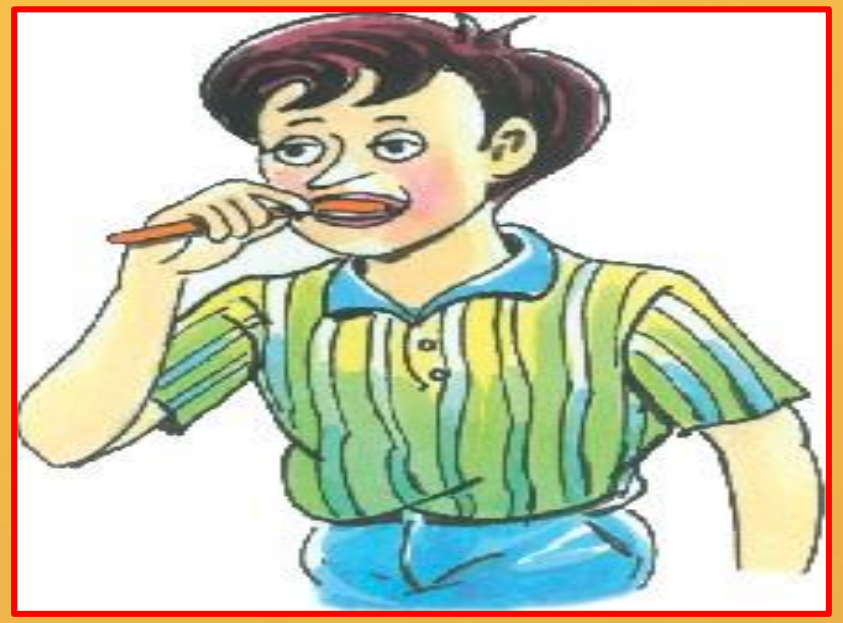

Clock

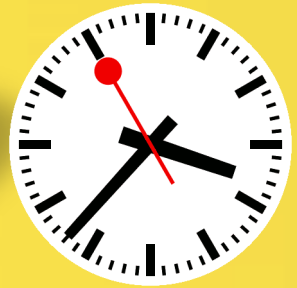

Observe the face of the clock.

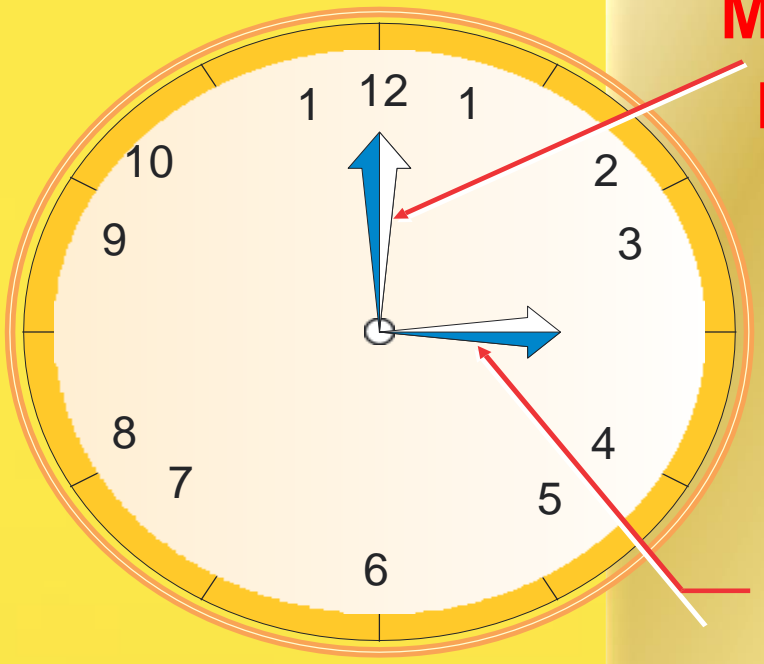

Numbers from 1 to 12 are shown on it.

MINUTE HAND

Hour hand

The clock has two hands.

The longer hand is the 'minute hand', which indicates time in minutes.

The shorter hand is the 'hour hand', which indicates time in 'hours'.

1 2 3 4 5 6 7 8 9 0 +

Reading the Clock

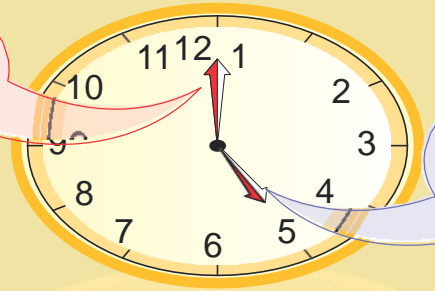

The minute hand is at 12.

The hour hand is at 5.

The time is **5 o’ clock.**

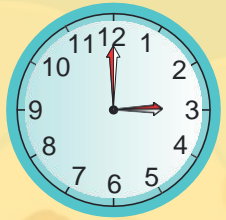

The minute hand is at 12. The hour hand is at 3. The time is **3 o’ clock**.

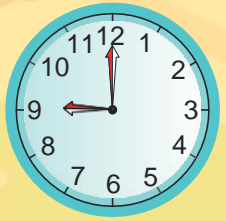

The minute hand is at 12.
The hour hand is at 9.
The time is **9 o’ clock**

Write the time shown on each clock :

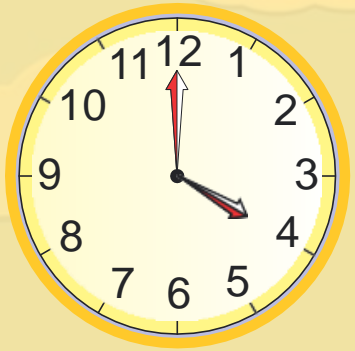

4 O'clock

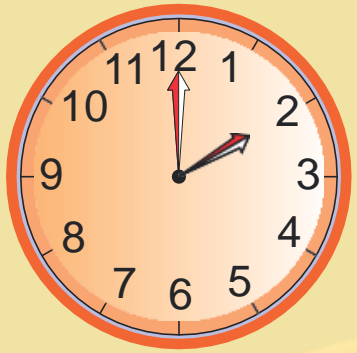

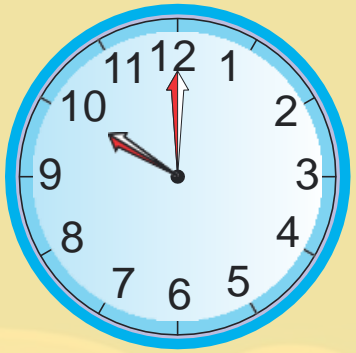

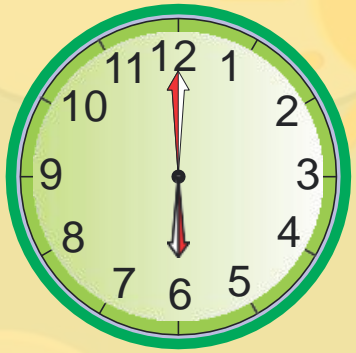

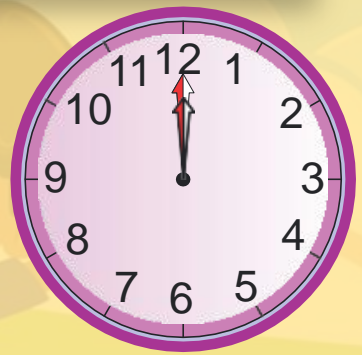

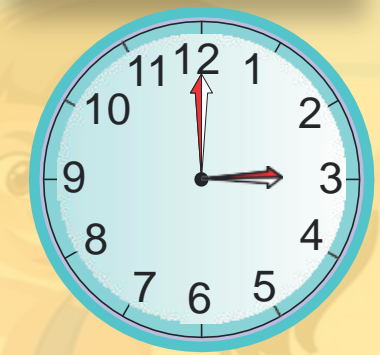

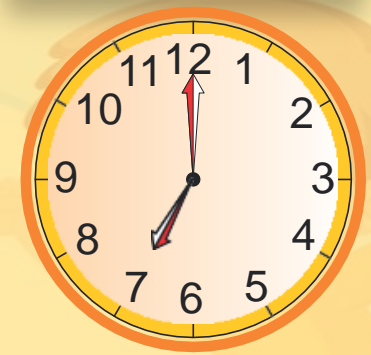

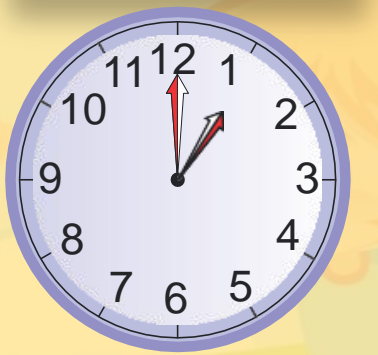