VISUALISING SOLID SHAPES

VIEWS OF 3D-SHAPES

EXERCISE

Q.1 Which among the following are nets for a cube :

(i) 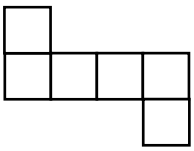

(ii) 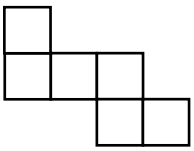

(iii) 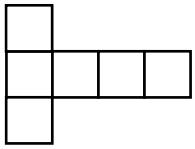

(iv) 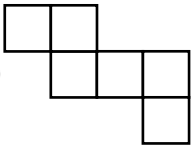

Q.2 Dice are cubes where the sum of number on opposite sides must be 8. Which of the following are dice ?

(i) 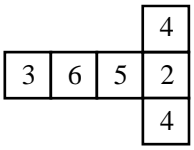

(ii) 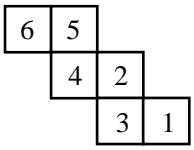

Q.3

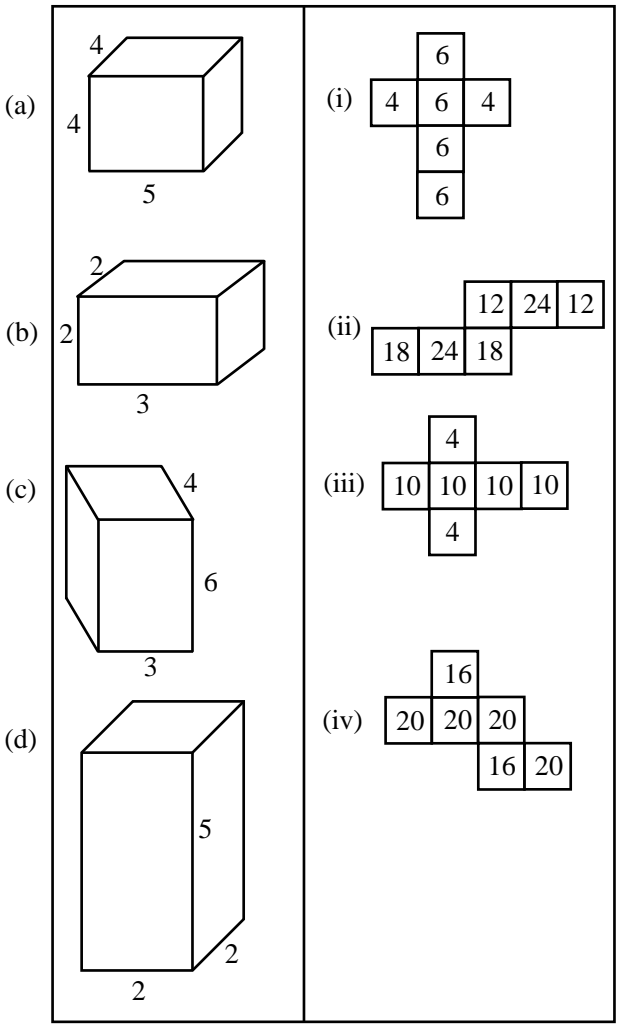

Match the following :

ANSWER KEY

1. (i), (ii) and (iii)

2. (i)

3. (a) : (iv),

(b) : (i),

(c) : (ii) and

(d) : (iii)