Lines and Angles

1. **Fill in the blanks.**

   a. A line has _____ end-points.

   b. A _____ has one end-point.

   c. An angle has _____ arms and _____ vertex.

   d. A _____ has a definite length.

   e. The symbol of angle is_____**.**

2. **Look at the given figures and count how many line segments you can see. Also write its name.**

   a.

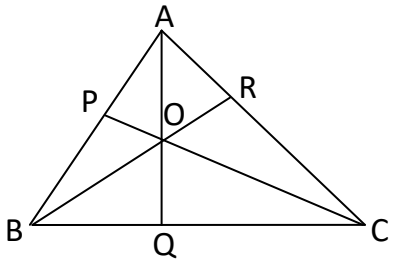

   b.

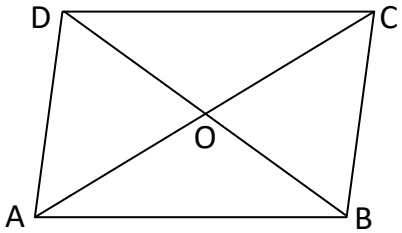

3. **i) Draw an angle ABC.**
   ii) Name the vertex of the angle so formed.
   iii) Name this angle in two other forms.

4. Write the vertex and arms for each of the following angles.

a.

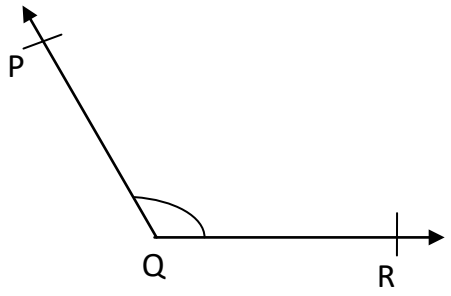

_____

b.

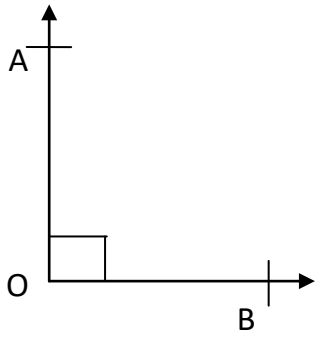

_____