# What is a Line Segment?

1. **Count the number of line segments in each of the following figures: and also write down the names of the line segments:**

**a.**

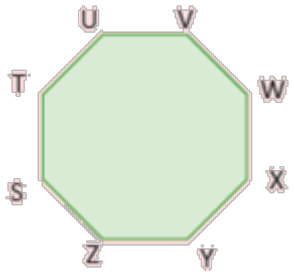


_____

**b.**

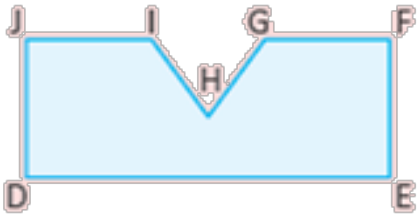


_____

**c.**

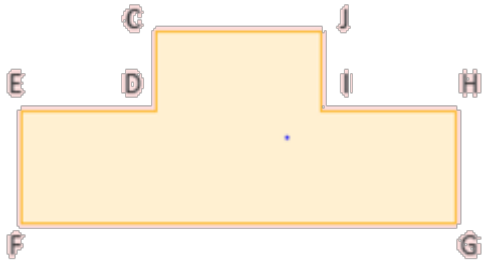


_____

**d.**

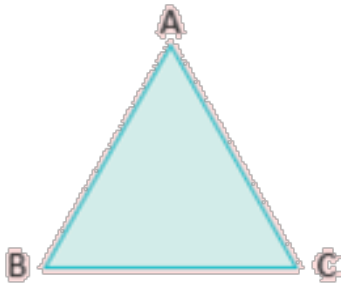


_____

**e.**

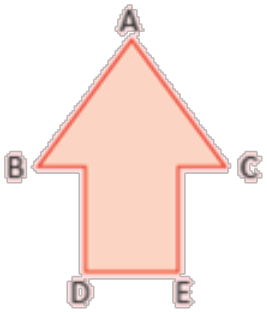


_____