Surfaces, Edges and Corners of Solids

1. **Draw the objects of the following shaped and write their properties.**

Name of Shape	Object	Properties
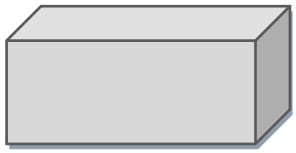		**Faces:** **Edges:** **Corners:**
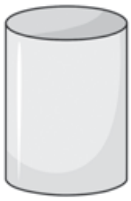		**Faces:** **Edges:** **Corners:**
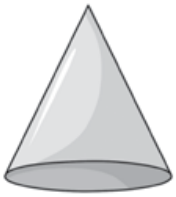		**Faces:** **Edges:** **Corners:**
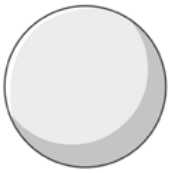		**Faces:** **Edges:** **Corners:**
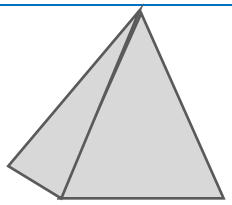		**Faces:** **Edges:** **Corners:**