Plane Figures (Rectangle, Square, Triangle, Circle)

1. **How many rectangles are there in the given figures?**

a.

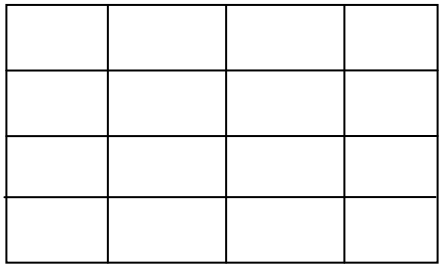

b.

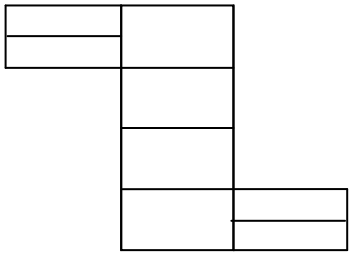

2. **How many triangles are there in the given figures?**

a.

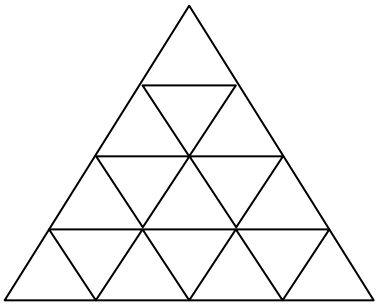

b.

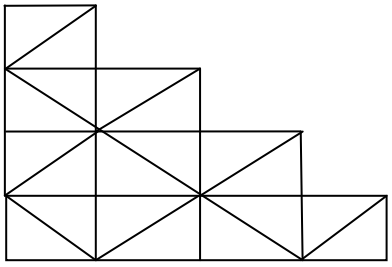

3. **How many circles are there in the given figures?**

a.

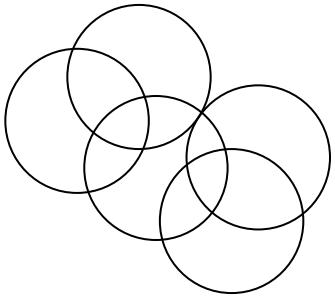

b.

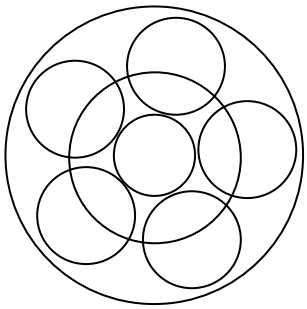

4. **How many squares are there in the given figures?**

a.

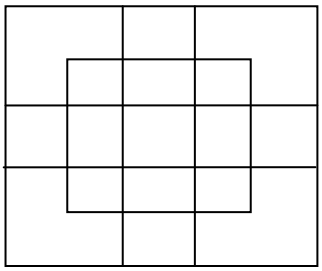

b.

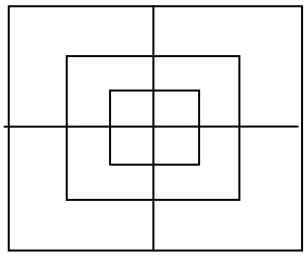