Creation of Shapes Using the Tangram

1. **Complete the following tiling pattern of a floor by using the tile 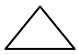 .**

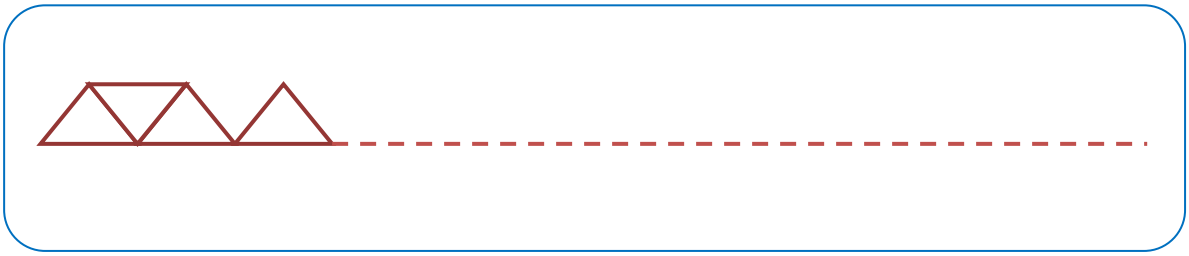

2. **Complete the following tiling pattern of a floor by using the tiles 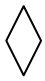 and 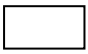 .**

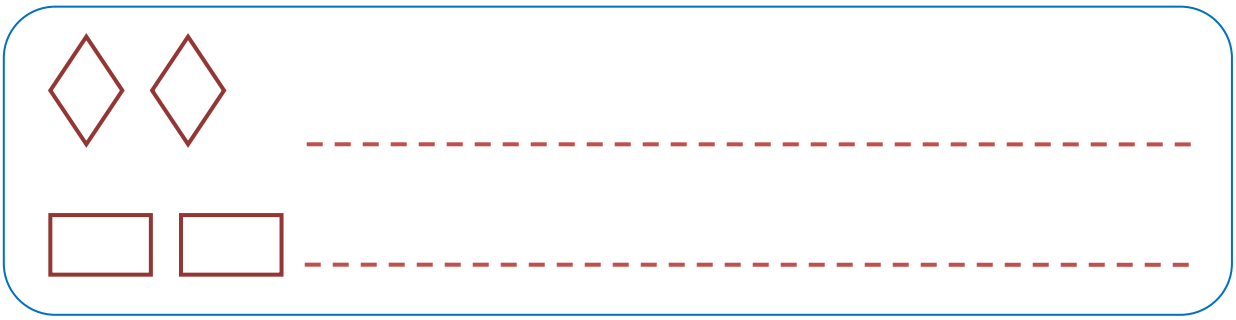

3. **Look at the following two floors. What is the difference between the two floors?**

a.

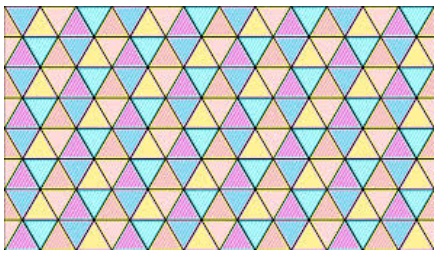

Floor 1

b.

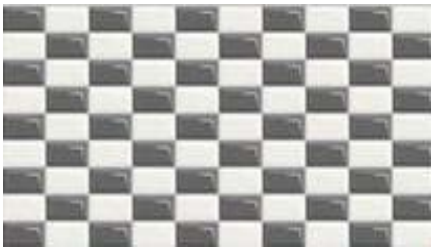

Floor 2