How to Read Clock to Find the Time in Hour, Half Hour or Quarter Hour

1. **Match the clock with their respective time.**

i) 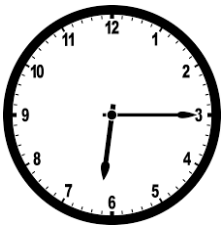	**Quarter past 4**	**8 : 15**
ii) 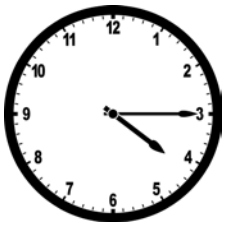	**Quarter past 6**	**11 : 45**
iii) 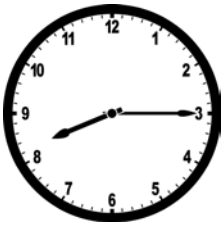	**Quarter past 9**	**6 : 15**
iv) 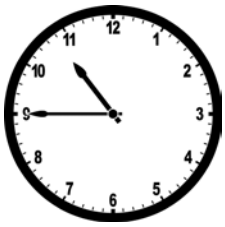	**Quarter past 8**	**8 : 45**
v) 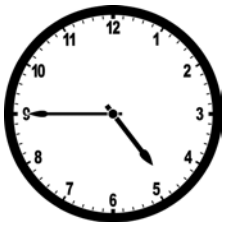	**Quarter past 12**	**4 : 45**
vi) 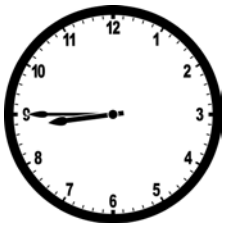	**Quarter past 5**	**4 : 15**