Data Handling

Exercise

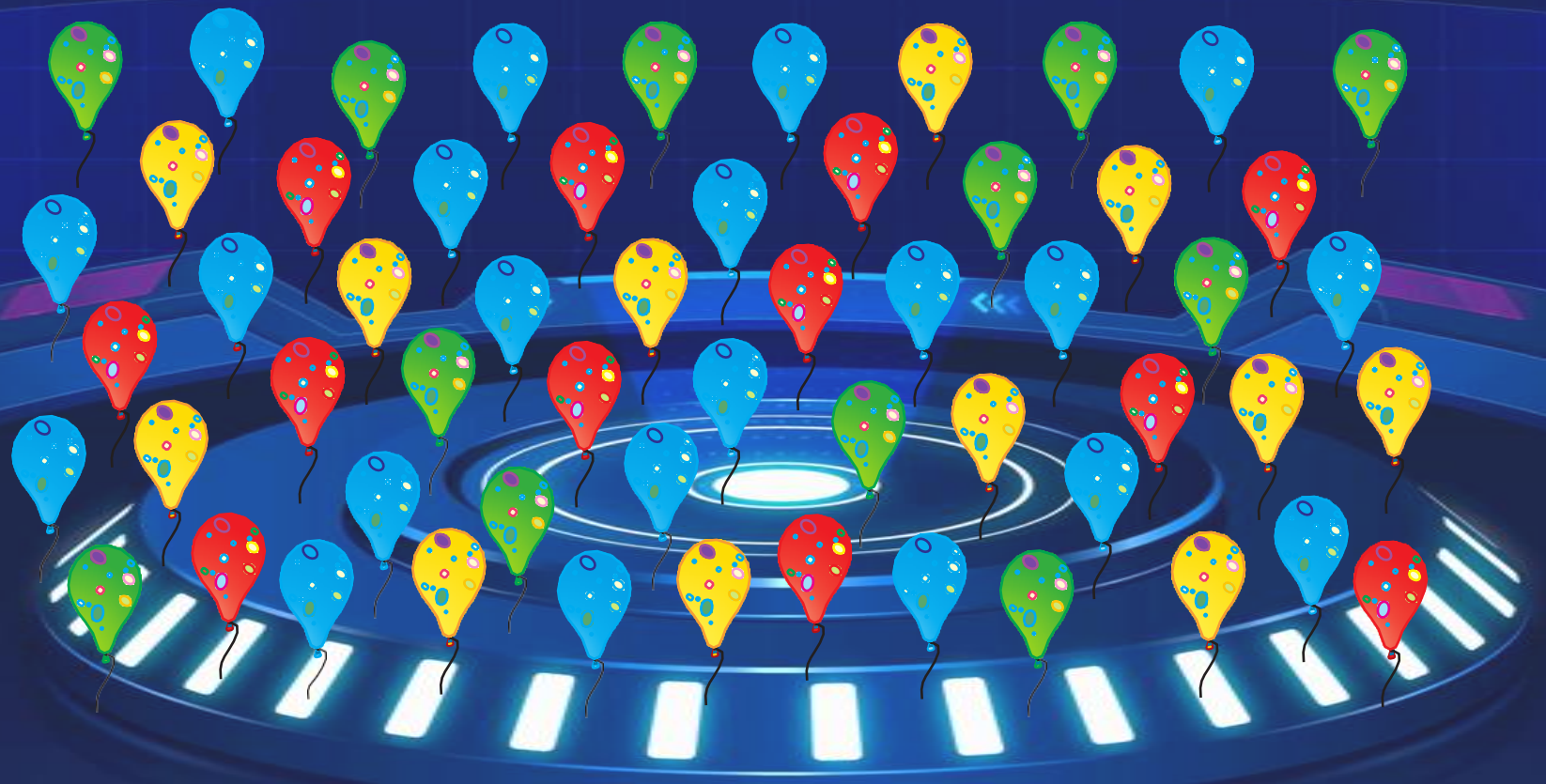

Count the number of balloons of each colour and fill in the placeholders given below :

Number of red balloons = 12

Number of blue balloons =

Number of yellow balloons =

Number of green balloons =

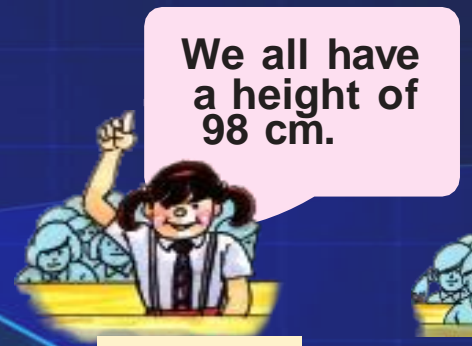

Group A

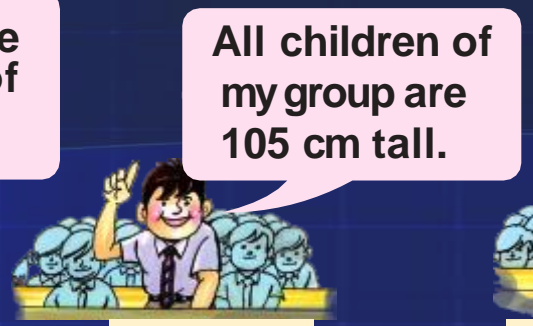

Group B

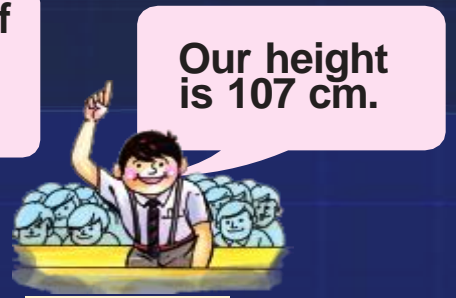

Group C

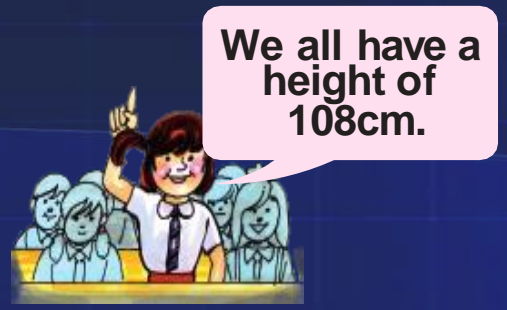

Group D

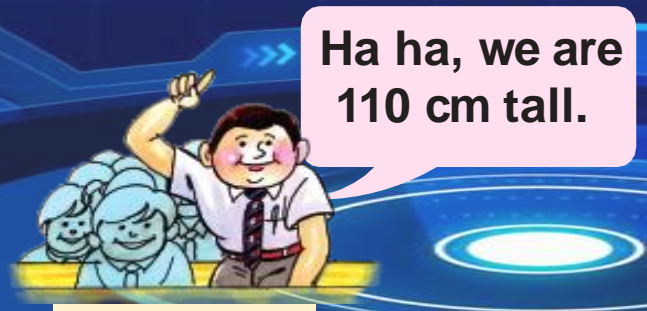

Group E

Fill in the blanks by drawing tally marks :

Groups	Measurement of Height	Number of Students	Tally Marks
A	98 cm	9	
B	105 cm	15	
C	107 cm	18	
D	108 cm	16	
E	110 cm	7	

Following are some children eating their favourite fruits.

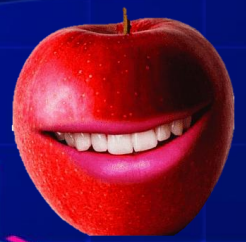

Apple

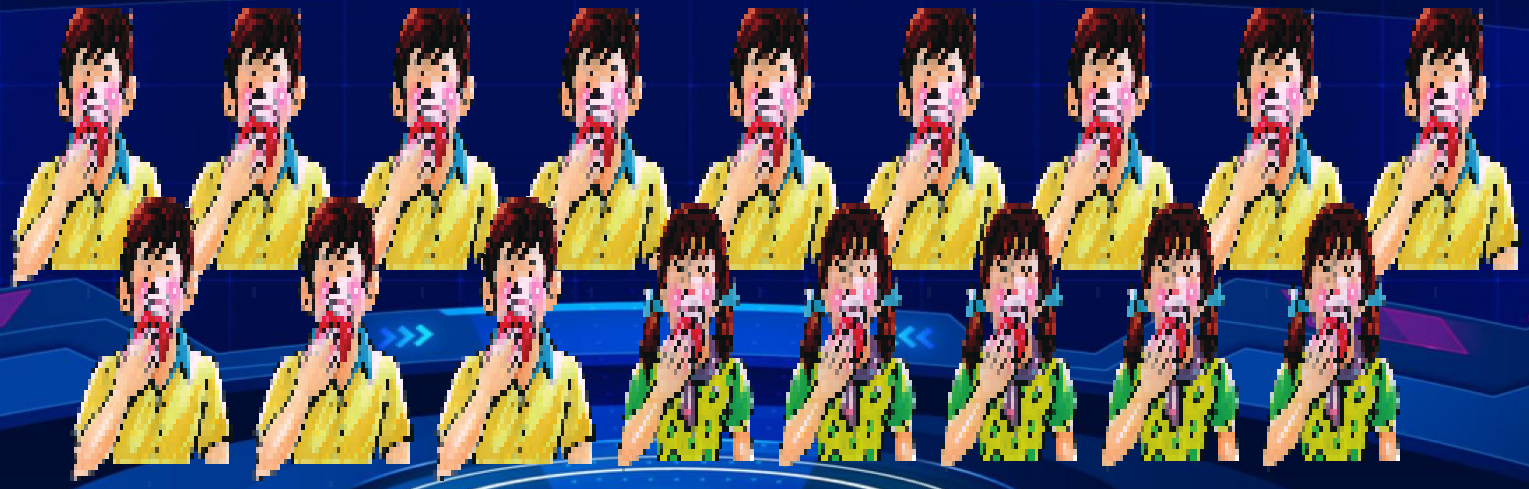

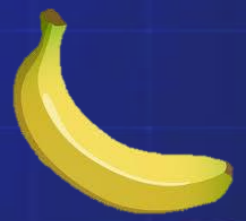

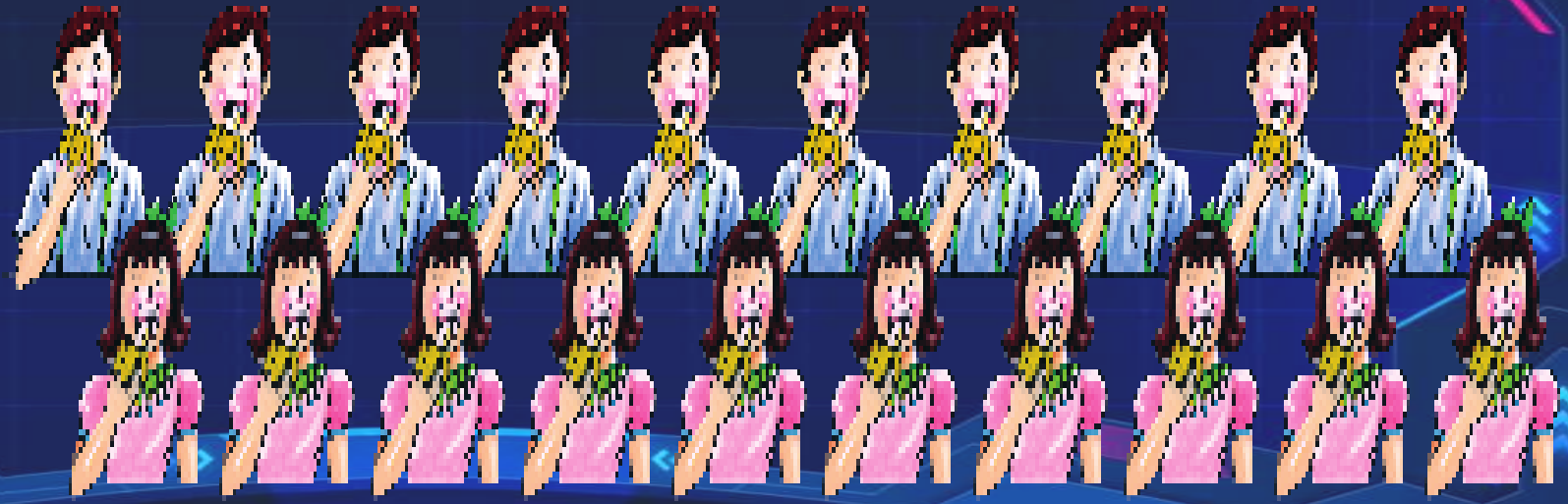

Banana

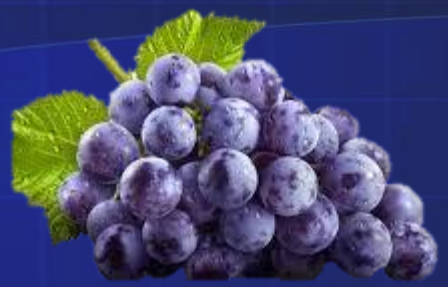

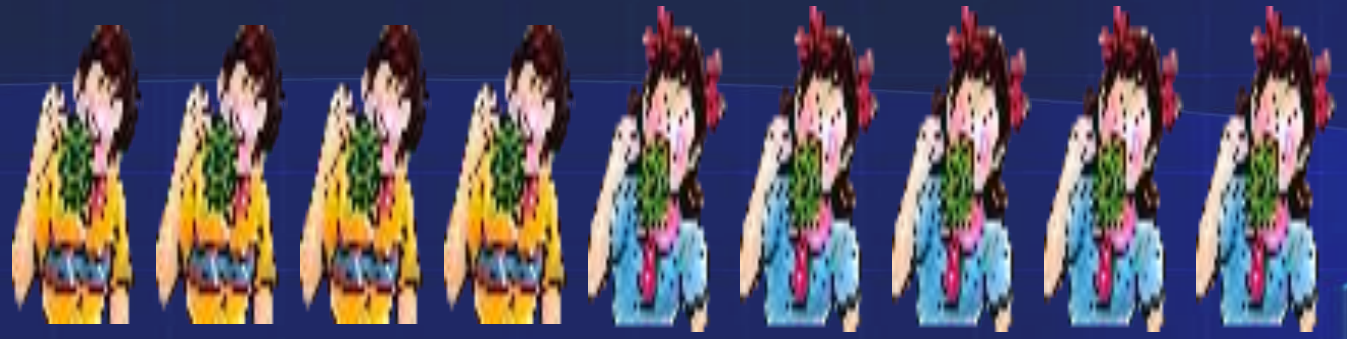

Grapes

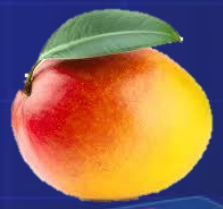

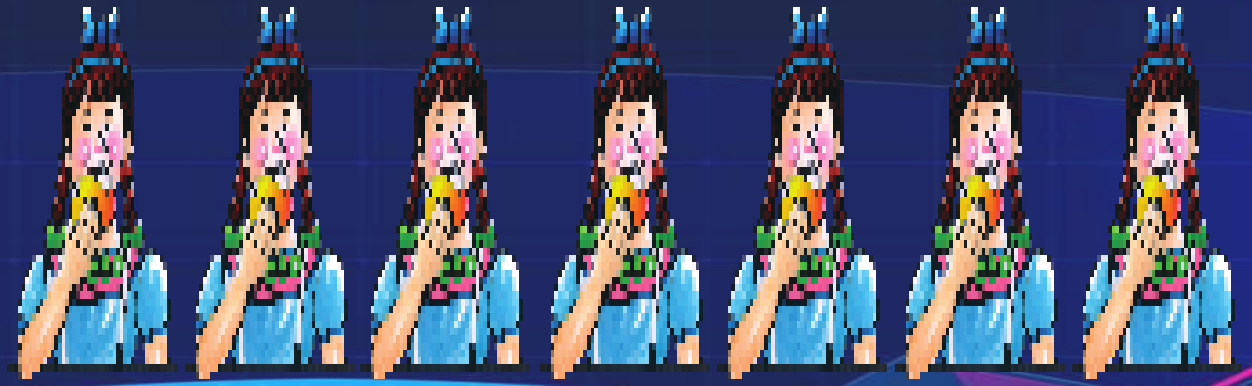

MANGO

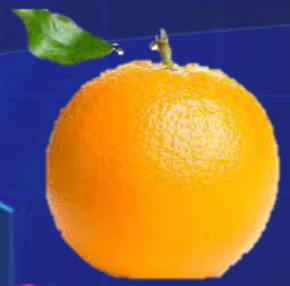

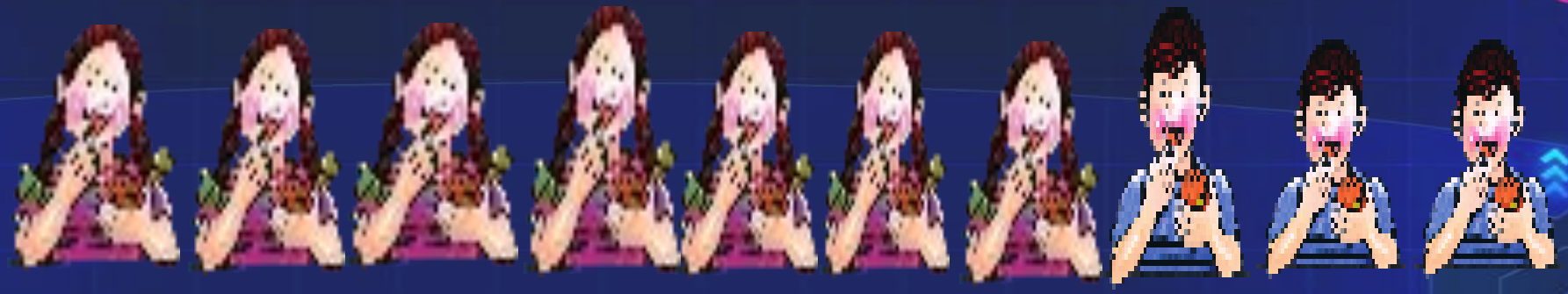

ORANGE

Fill in the placeholders :

Favourite fruits	Apple 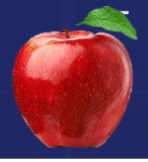	Mango 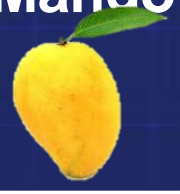	Banana 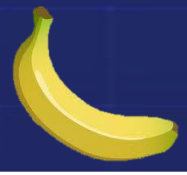	Grapes 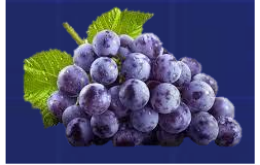	Orange 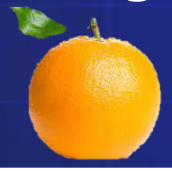
Number of children	17				

Answer the following :

How many children are eating orange as their favourite fruit ?

10

Answer the following :

How many children are eating banana as their favourite fruit ?

Answer the following :

Which fruit is liked by most children ?

Answer the following :

Which fruit is liked by least children ?

Do the following :

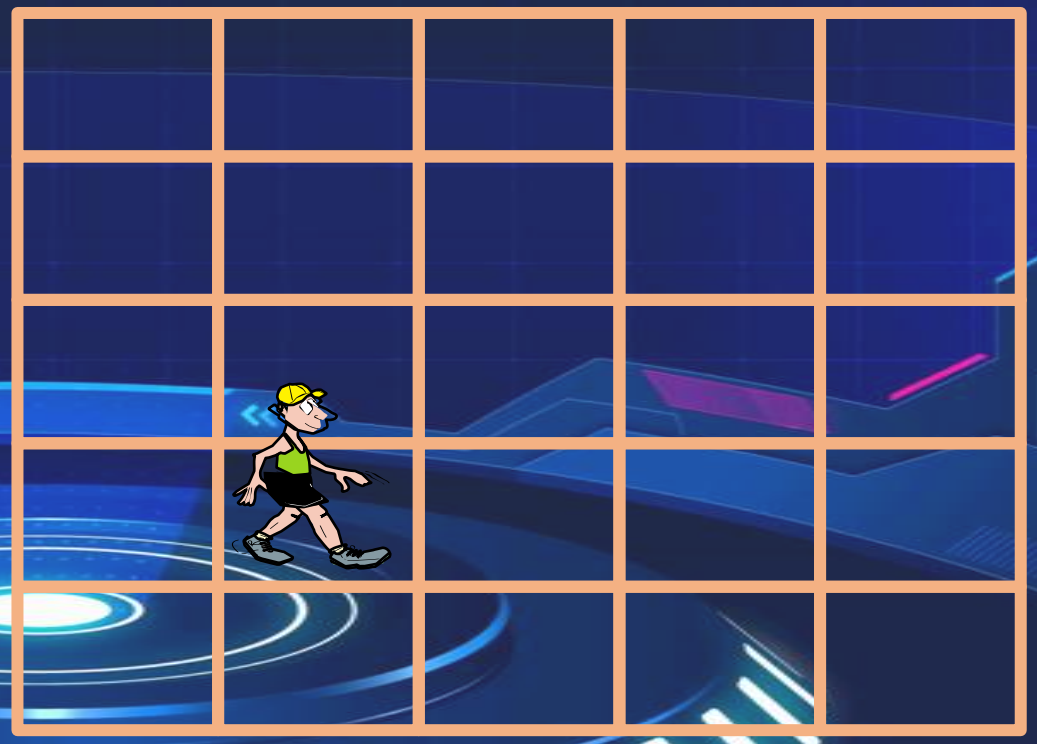

A boy walks

3 blocks right

3blocks up

4blocks left.

Show the path with red arrows.

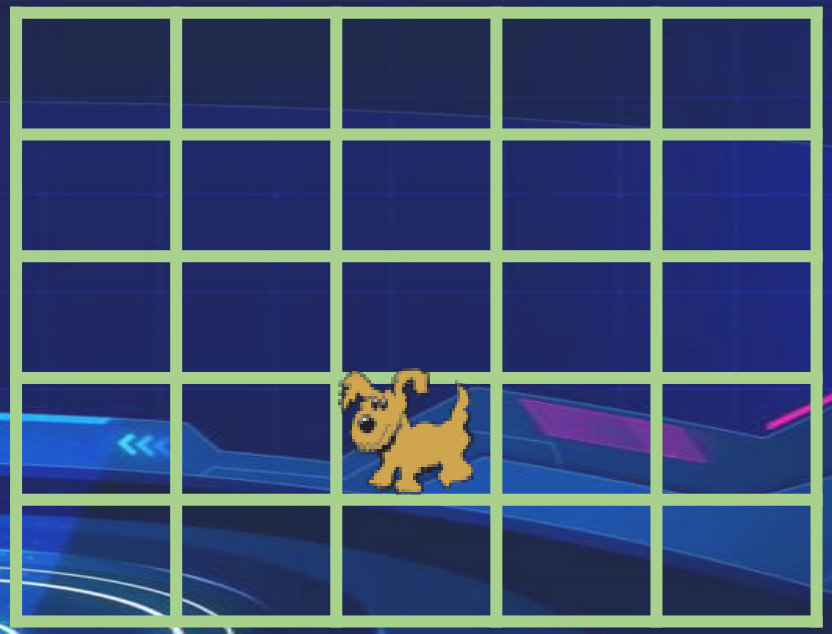

A dog walks

2 blocks left
1 block up
3 blocks right.

Show the path with red arrows.