Measures of Time

Exercise

Write the time shown on each clock :

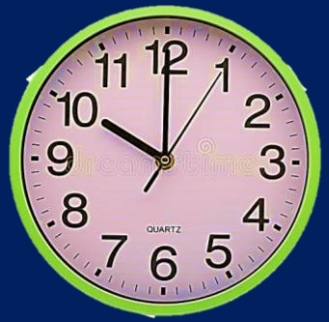

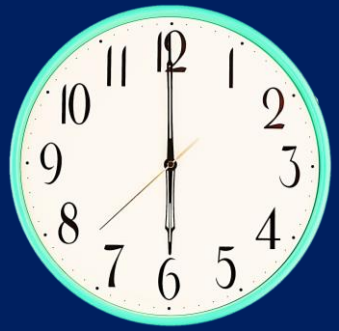

Read each clock and write the time in the box :

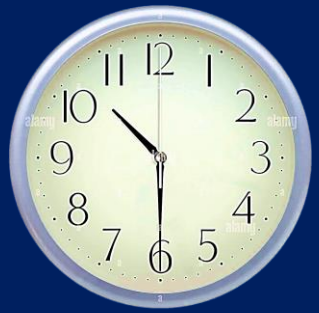

Half – past 10

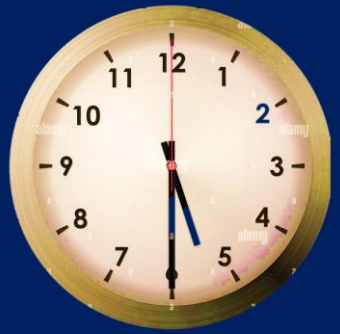

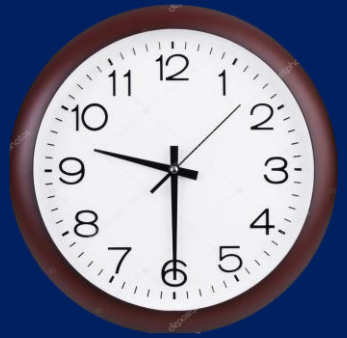

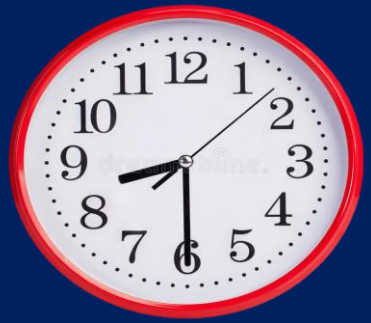

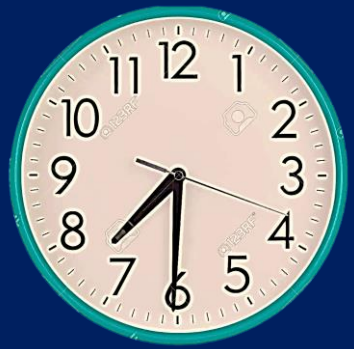

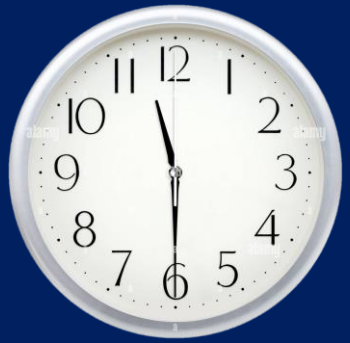

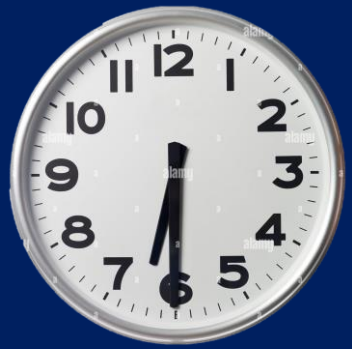

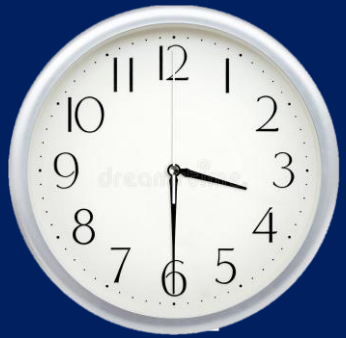

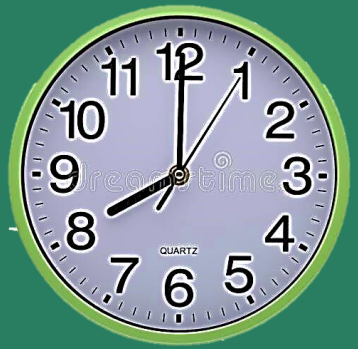

8 O’clock

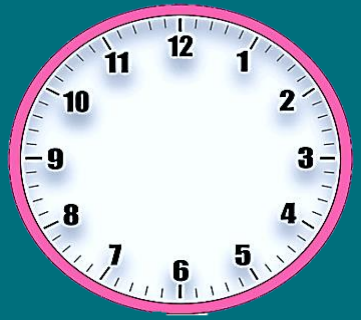

6 O’clock

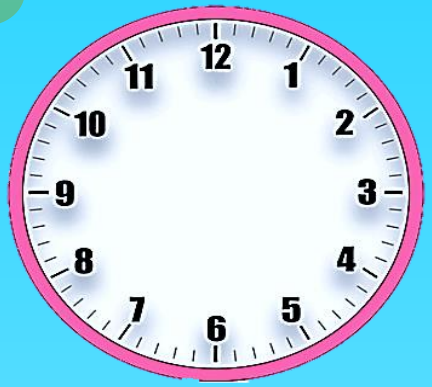

Half past 6

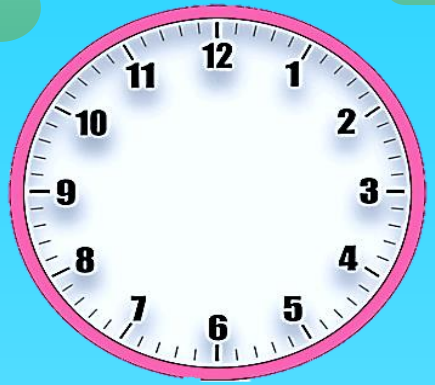

Half past 3

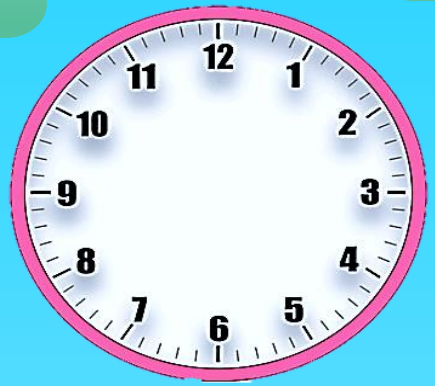

Half past 9

Match the clocks with the times :

Column A	Column B
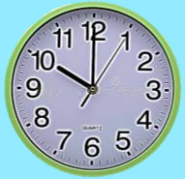	Half past 9
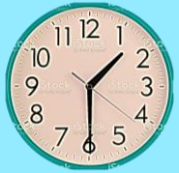	10 O’ clock
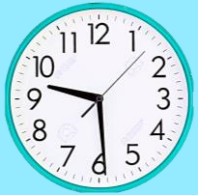	Half past 1

Answer the following questions :

1. Which day comes after Monday ? Tuesday
2. Which day comes after Saturday ?
3. Which day comes after Wednesday?
4. Which day comes before Sunday ?
5. Which day comes before Tuesday ?

Fill in the blanks :

1. The day before Monday was . .Sunday....
2. If today is Saturday, yesterday was..... and tomorrow will be.....
3. The day which comes after Tuesday is.....

Fill in the blanks :

1. The calendar given in the previous page is meant for the year..... 2019
2. A year has ..... months.
3. April comes after ..... .

4. July comes after ..... .

5. Which is the ninth month of the year ?.....

6. Which is the sixth month of the year ? .....

7. Which is the fifth month of the year ? .....

8. Which is the first month of the year ? .....

9. November comes before .....

10. December comes after .....

11. October comes after .....

12. January comes before .....

Fill in the boxes :

1. Wednesday comes after Tuesday.
2. _____ comes after Thursday.
3. _____ comes after February.
4. _____ comes after September.

1 2 3 4

5. The seventh month of a year is

6. The eighth month of a year is

7. The last month of a year is

8. The Republic Day falls in a month of

1 2 3 4

9. The Teacher’s Day falls in the month of

10. The Independence Day falls in the month of

11. Your birthday falls in the month

12. ____ months make a year.

13. ____ days make a week.

14. The month April has _____ days.

15. The month July has _____ days.

16. The Gandhi Jayanti falls in the month of _____ .