Data Handling

Observing Data

1.

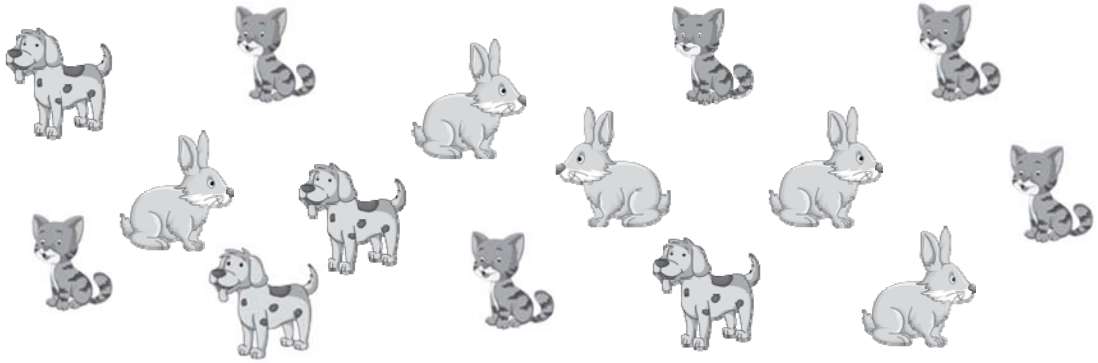

Find out how many of each animal.

Animal	**Dog**	**Cat**	**Rabbit**
Number	_____	_____	_____

Answer these questions.

a. Which animal is most in number? (_____)

b. Which animal is least in number? (_____)

2. **Find out how many students in your class have their names–**

a. Beginning with F (_____)

b. Beginning with S (_____)

c. Beginning with K (_____)

d. Beginning with other letters. (_____)

e. Out of the letters, F, K, S which is the most common? (_____)

f. Which is the least common? (_____)

Picture Grap

3. **Study the picture graph. Answer these question.**

Our Class Favourite Sports

Cricket	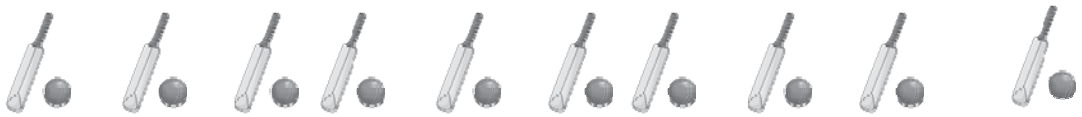
Soccer	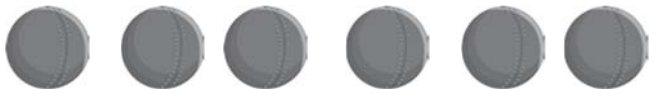
Basket ball	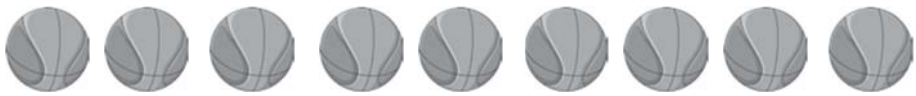
Base ball	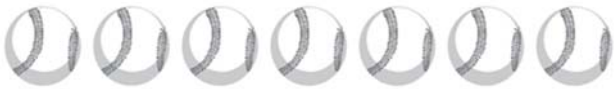

1 picture = 1 person

a. **Write how many children like each sport.**

i. 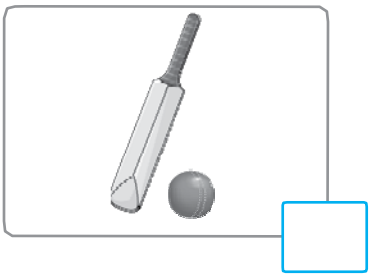

ii. 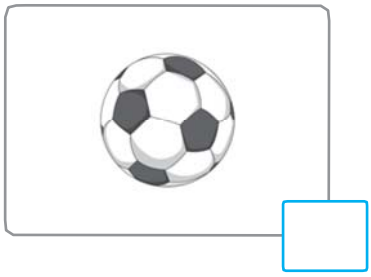

iii. 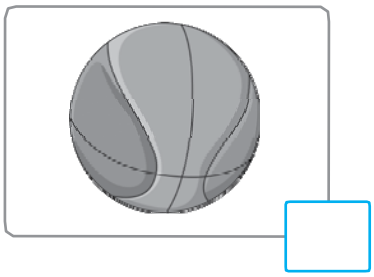

iv. 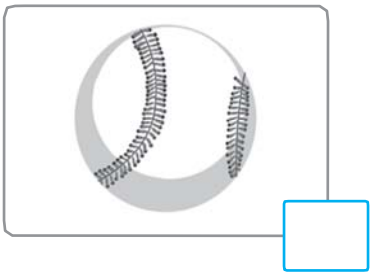

b. **Which sport does our class like the least?**

_____

c. **Which sport does our class like the most?**

_____

4. **Make a picture graph showing the birthdays of your family and friends in different months of a year.**