9 AREAS OF PARALLELOGRAMS AND TRIANGLES

EXERCISE 9.1

Q.1.

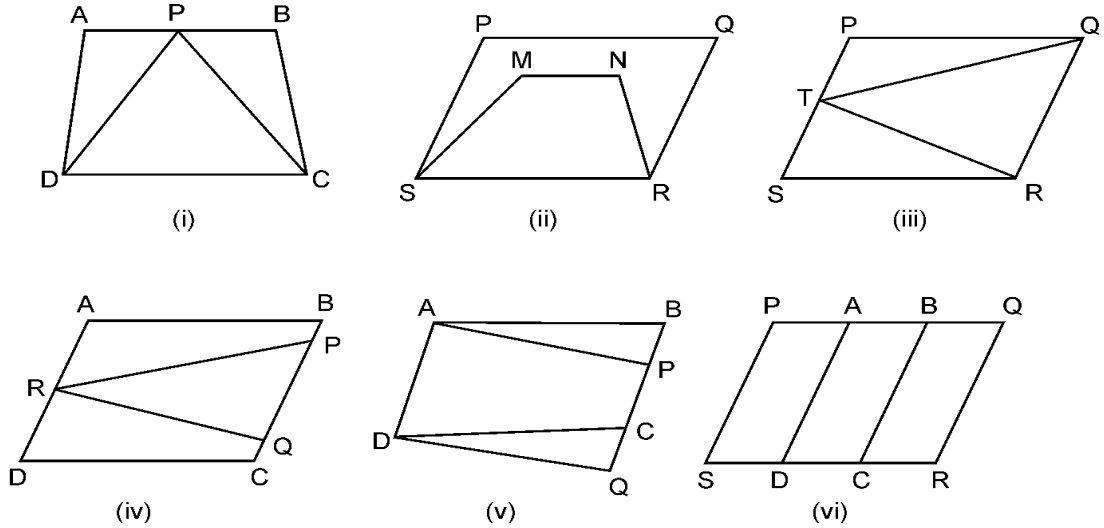

Which of the following figures lie on the same base and between the same parallels. In such a case, write the common base and the two parallels.

Sol. (i) Base DC, parallels DC and AB
(iii) Base QR, parallels QR and PS
(v) Base AD, parallels AD and BQ.